ZSL
Zentrum für Schulqualität
und Lehrerbildung
Baden-Württemberg

aim
INNOVATIVE
BILDUNG

MATERIALBOX

Darstellen
Modellieren
Problemlösen
Argumentieren
Kommunizieren

Größen und Messen
Daten, Häufigkeit und Wahrscheinlichkeit
Raum und Form
Zahlen und Operationen

BP
2016

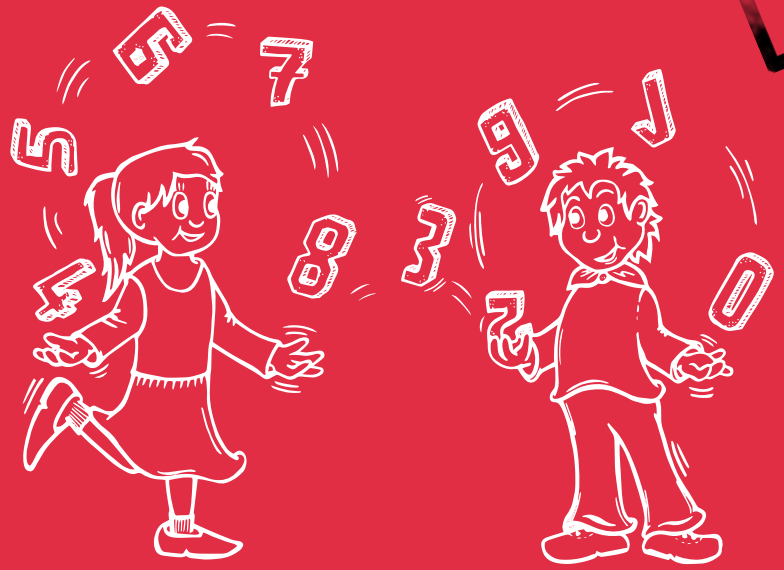

SINUS PROFIL MATHEMATIK AN GRUNDSCHULEN

SINUS-Box 5:
Von Enten, Fröschen, Marienkäfern und Spinnen

Problemhaltige Sachaufgaben strukturiert lösen lernen
Klasse 1 (bis 4)

Materialpaket Klasse 1

-

Frösche und Enten

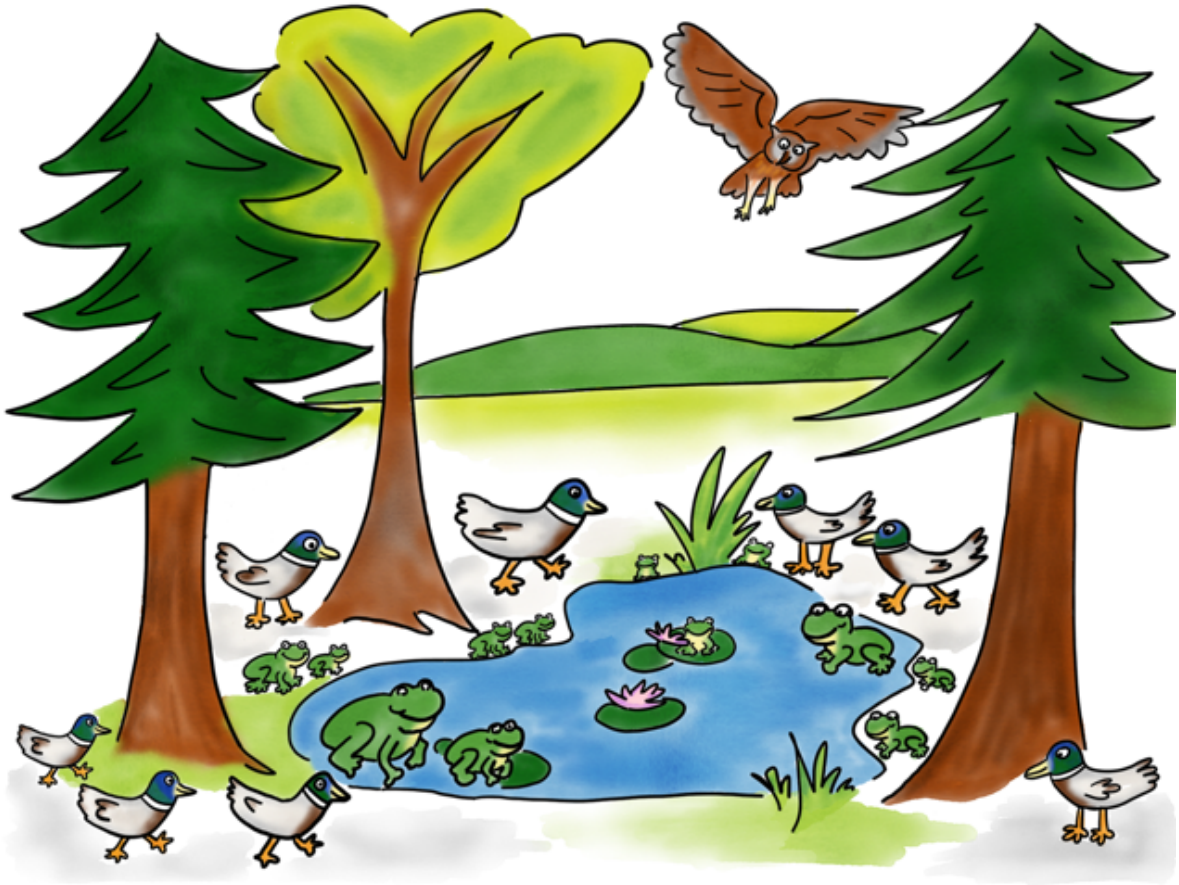

CC BY 4.0 SINUS Profil Mathematik an Grundschulen

ZSL

Name:_____ Datum:_____

10 Beine

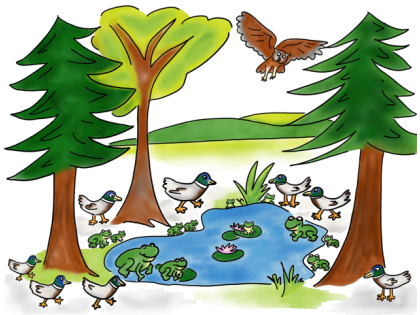

Eine Eule fliegt über den See im Wald. Dort leben Enten und Frösche. Einige davon sitzen am Ufer. Die Eule zählt 10 Beine. Wie viele Frösche und Enten könnten es sein?

CC BY 4.0 SINUS Profil Mathematik an Grundschulen

Name:_____ Datum:_____

20 Beine

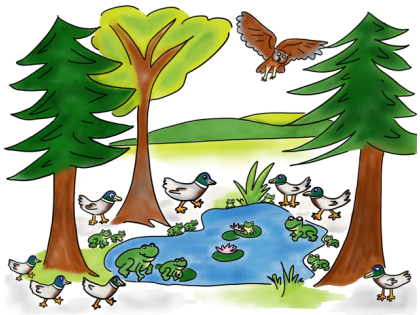

Eine Eule fliegt über den See im Wald. Dort leben Enten und Frösche. Einige davon sitzen am Ufer. Die Eule zählt 20 Beine. Wie viele Frösche und Enten könnten es sein?

CC BY 4.0 SINUS Profil Mathematik an Grundschulen

Name:_____ Datum:_____

32 Beine

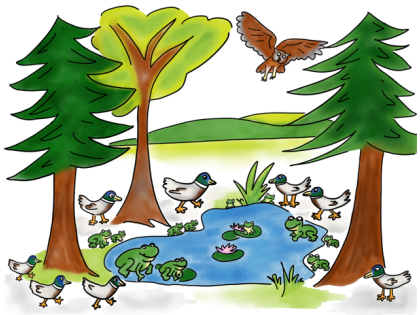

Eine Eule fliegt über den See im Wald. Dort leben Enten und Frösche. Einige davon sitzen am Ufer. Die Eule zählt 32 Beine. Wie viele Frösche und Enten könnten es sein?

CC BY 4.0 SINUS Profil Mathematik an Grundschulen

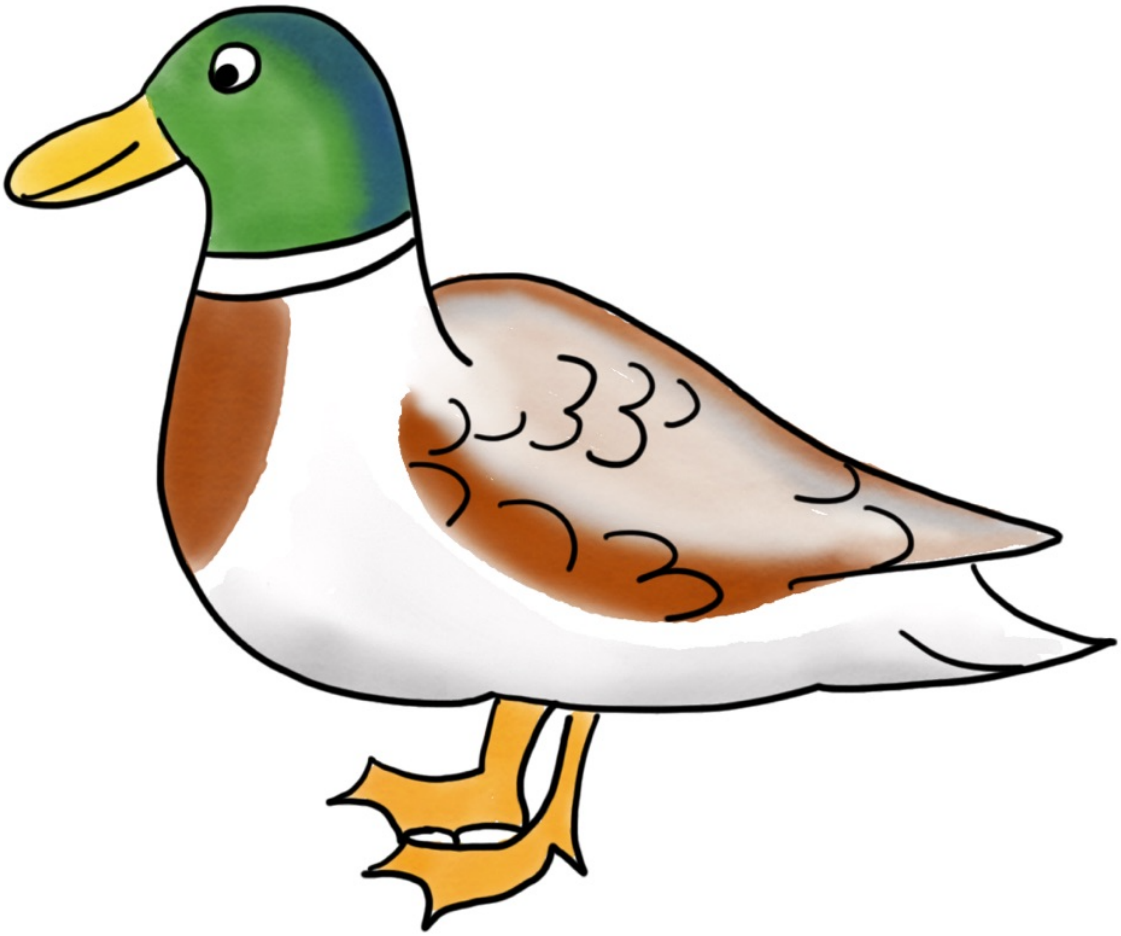

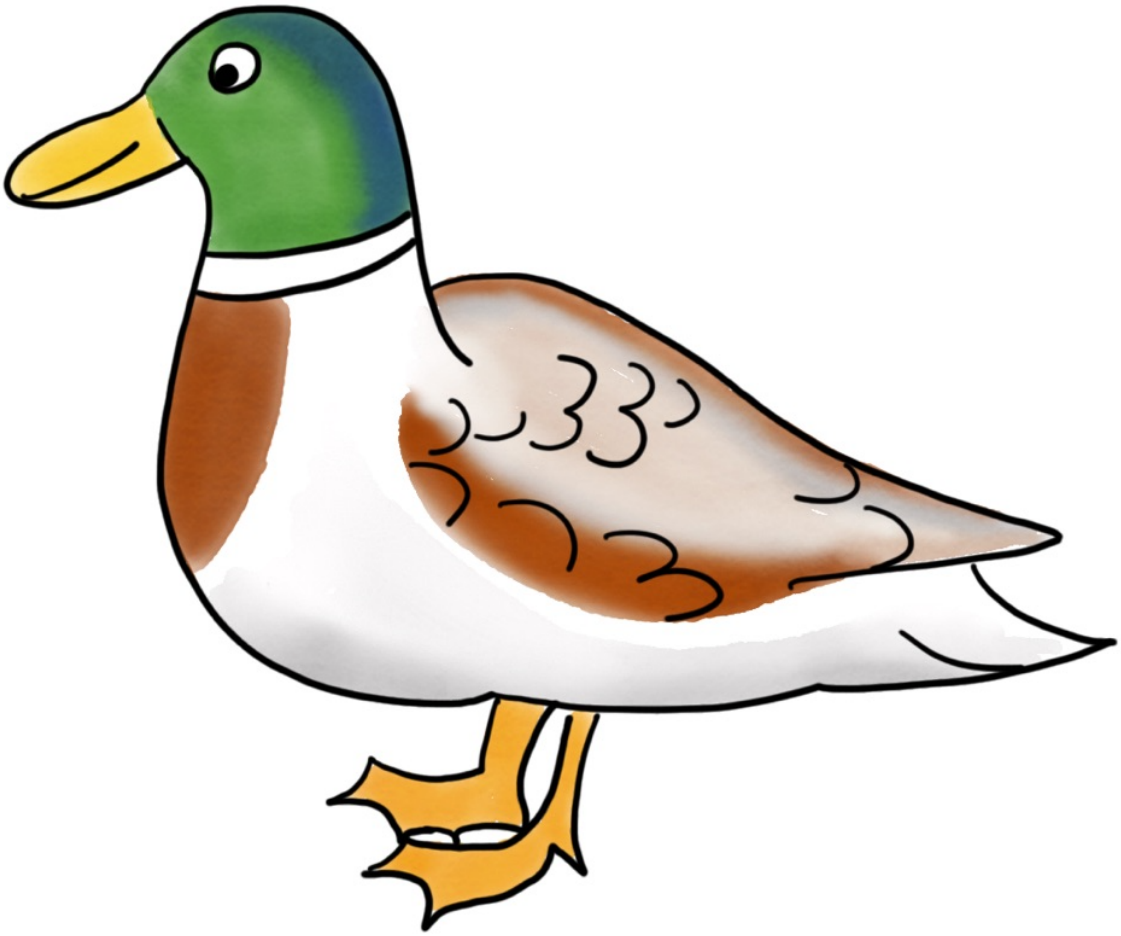

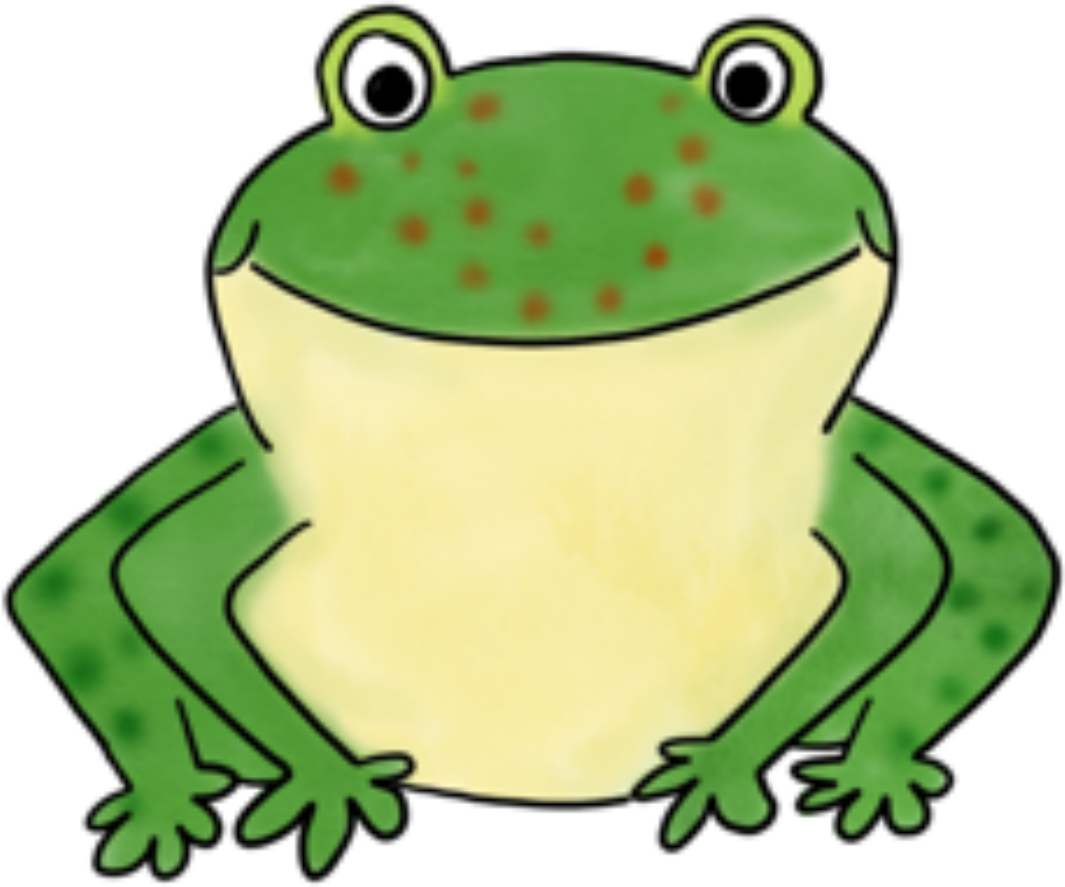

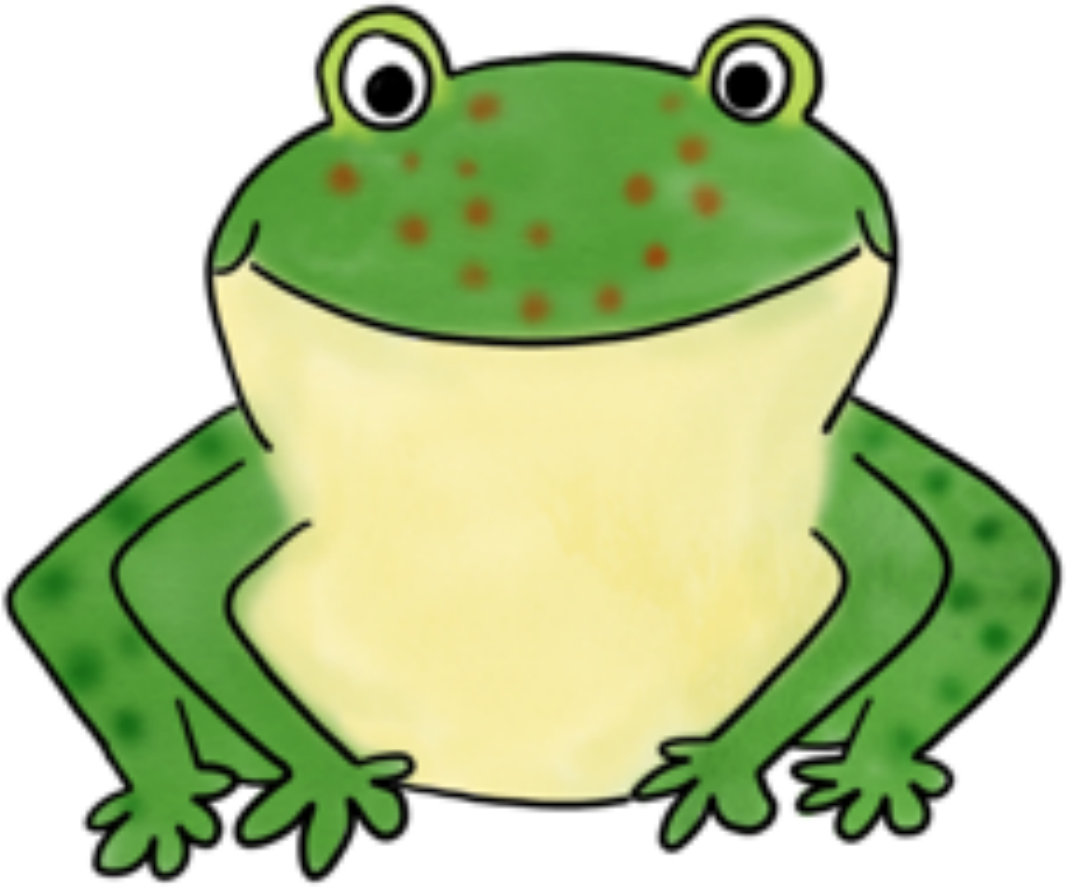

Vorlage – Ente

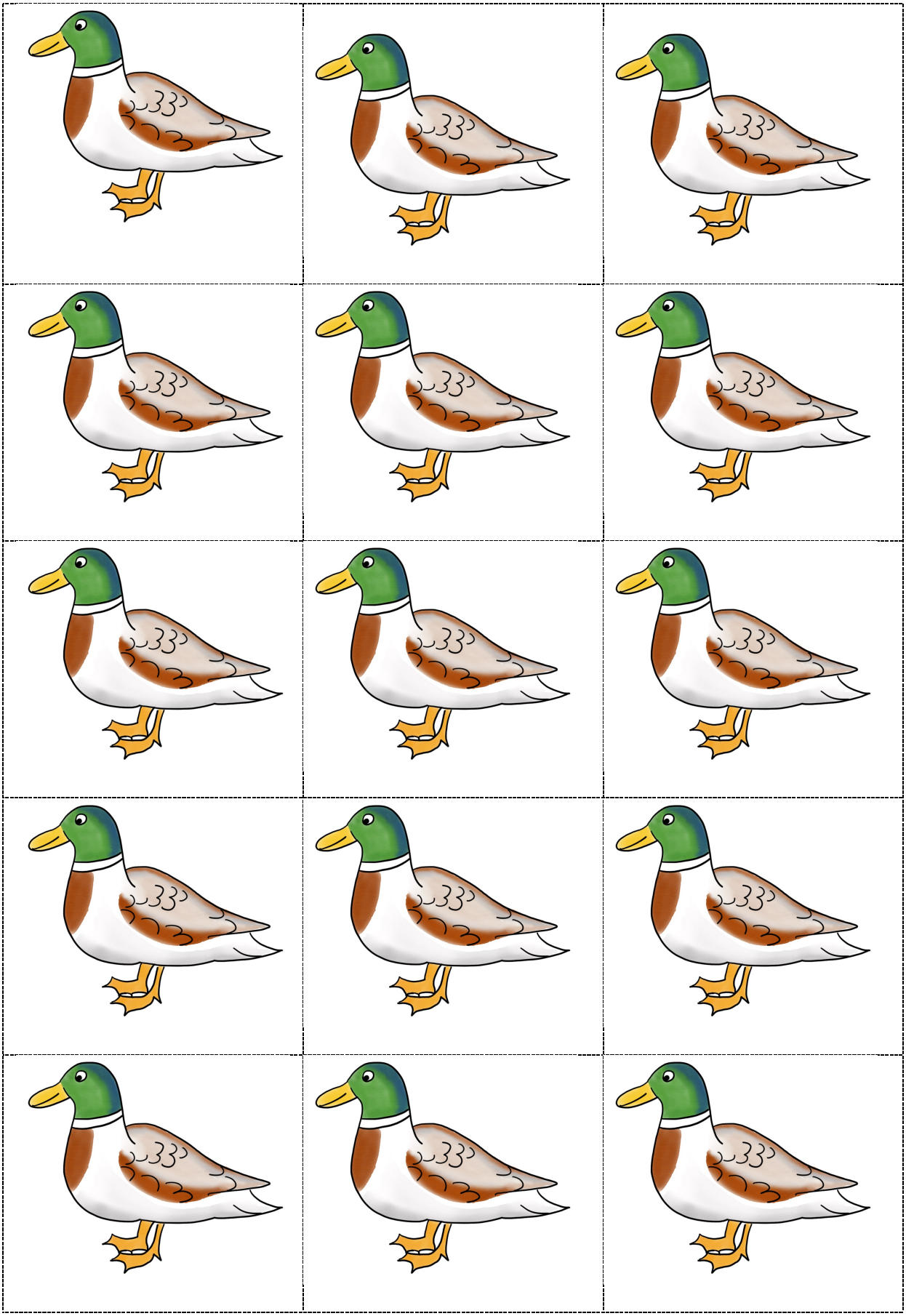

Vorlage – Frösche

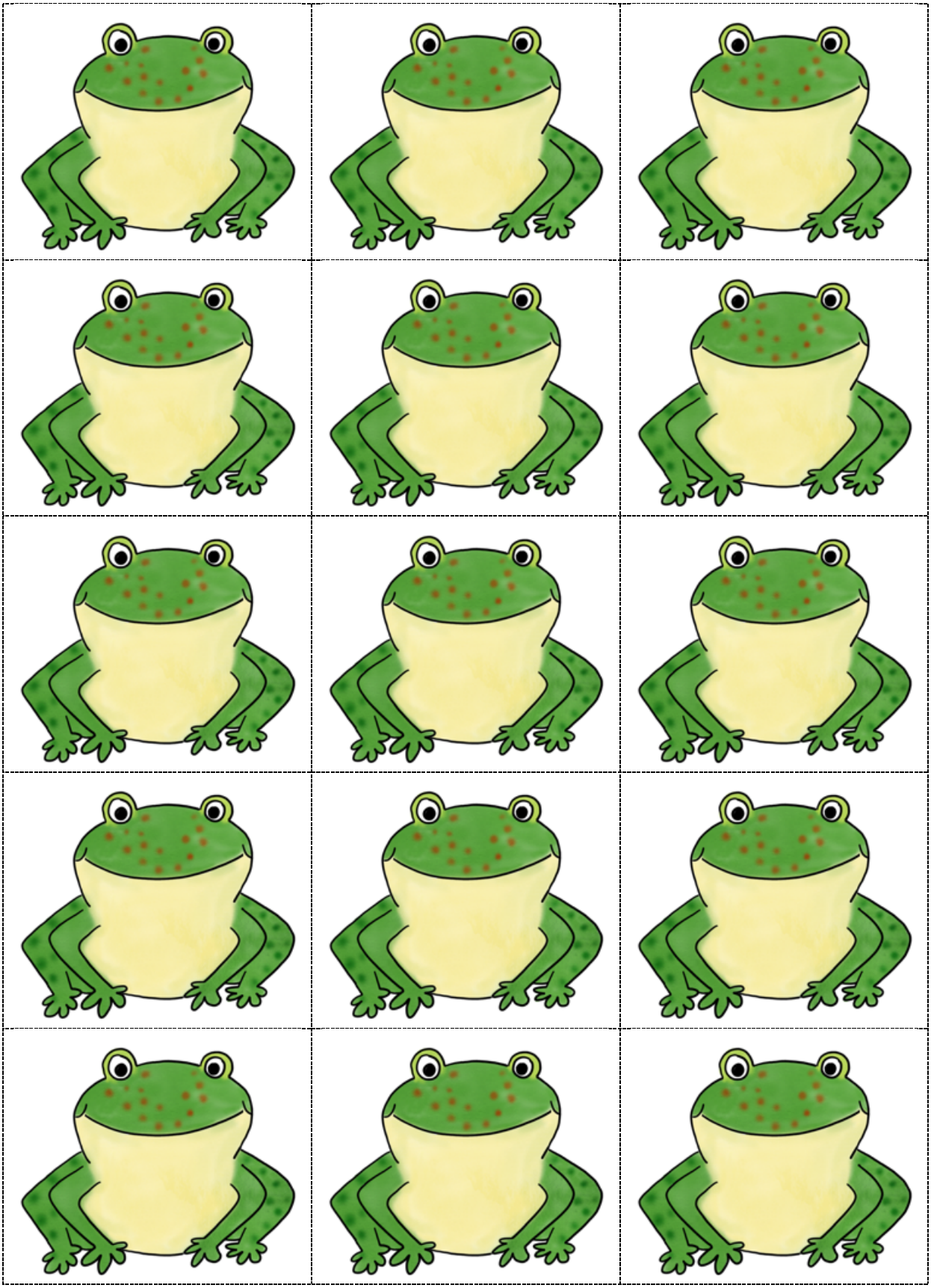

Vorlage – Trefferstreifen

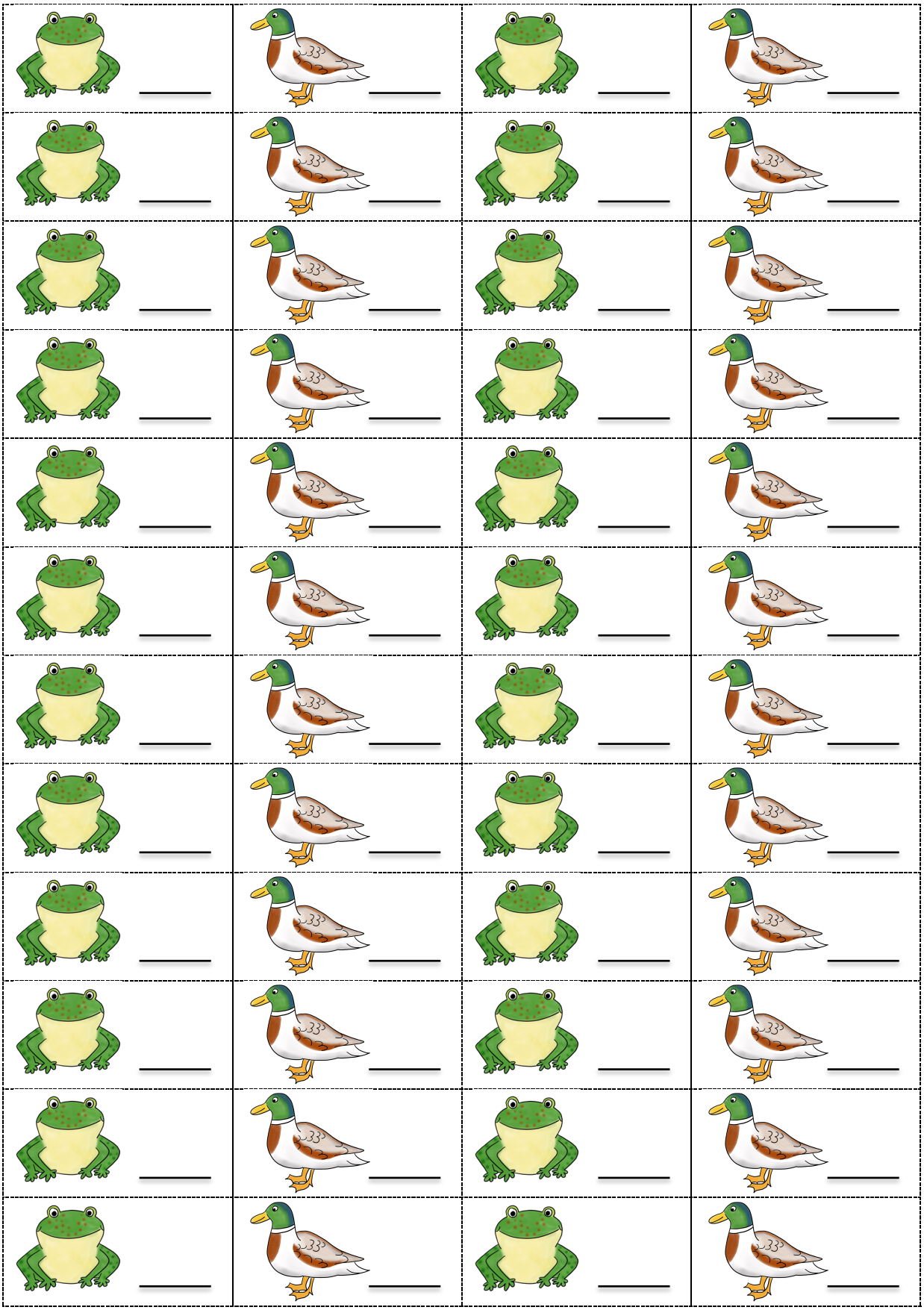

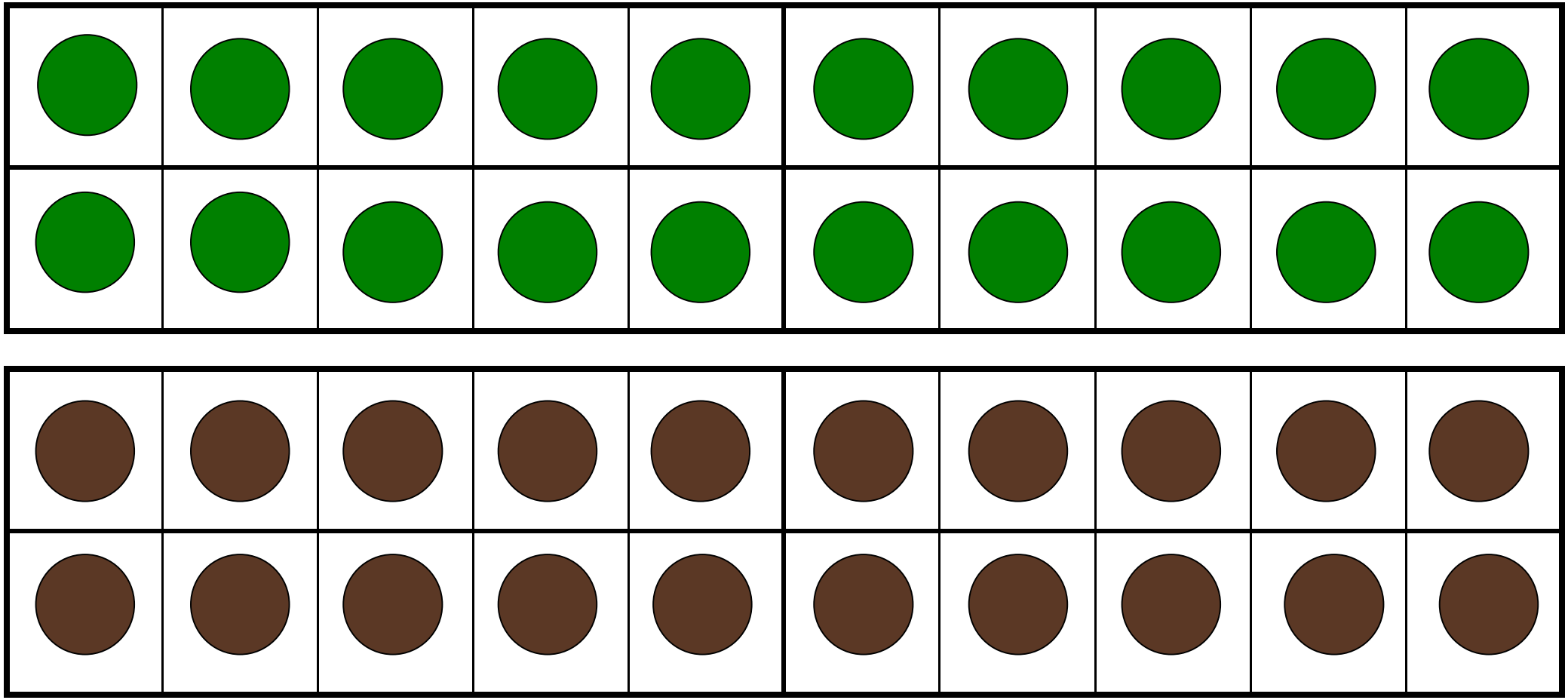

Materialpaket Klasse 2

-

Kühe und Hühner

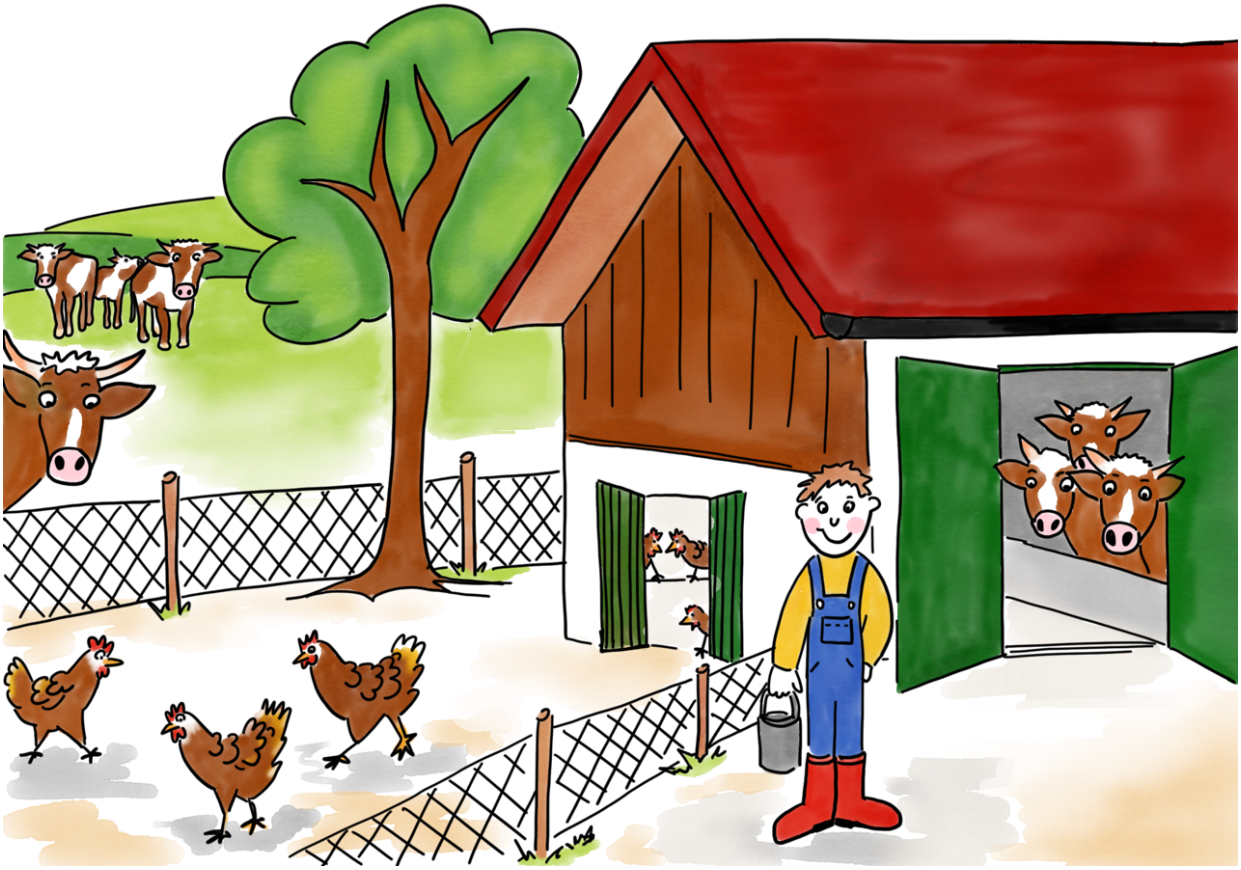

CC BY 4.0 SINUS Profil Mathematik an Grundschulen

ZSL

Name:_____ Datum:_____

20 Beine

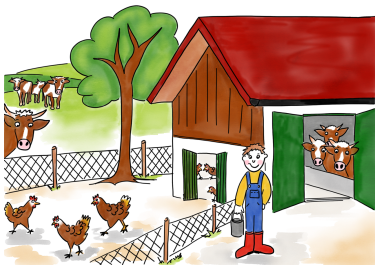

Ein Bauer hat auf seinem Hof Kühe und Hühner.
Einige davon sind im Stall. Der Bauer zählt 20 Beine.
Wie viele Kühe und Hühner könnten es sein?

CC BY 4.0 SINUS Profil Mathematik an Grundschulen

Name:_____ Datum:_____

32 Beine

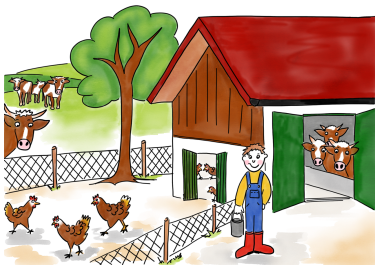

Ein Bauer hat auf seinem Hof Kühe und Hühner.
Einige davon sind im Stall. Der Bauer zählt 32 Beine.
Wie viele Kühe und Hühner könnten es sein?

CC BY 4.0 SINUS Profil Mathematik an Grundschulen

Name:_____ Datum:_____

48 Beine

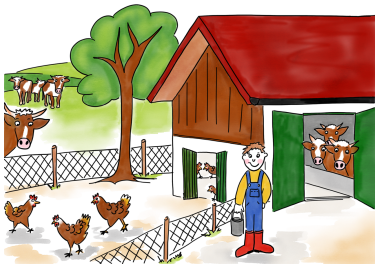

Ein Bauer hat auf seinem Hof Kühe und Hühner.
Einige davon sind im Stall. Der Bauer zählt 48 Beine.
Wie viele Kühe und Hühner könnten es sein?

CC BY 4.0 SINUS Profil Mathematik an Grundschulen

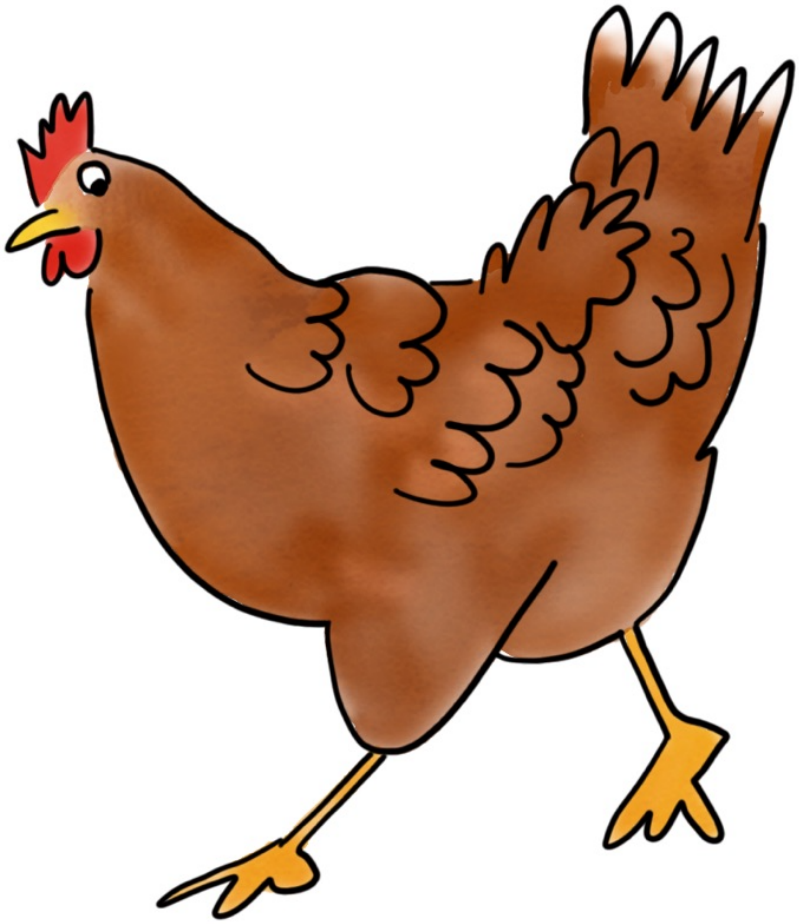

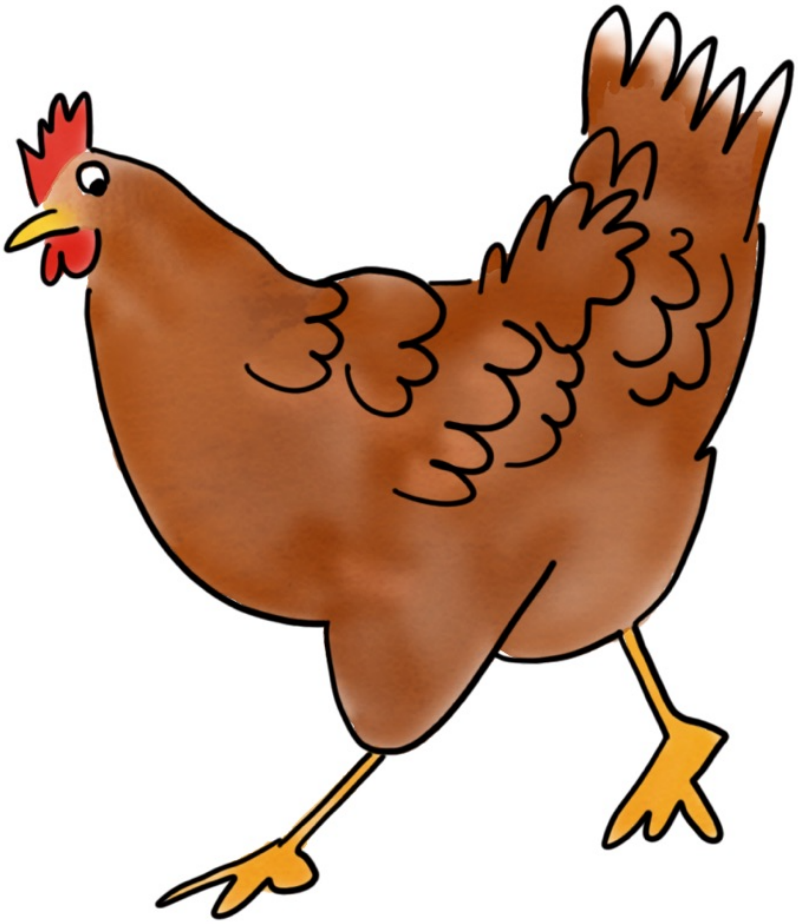

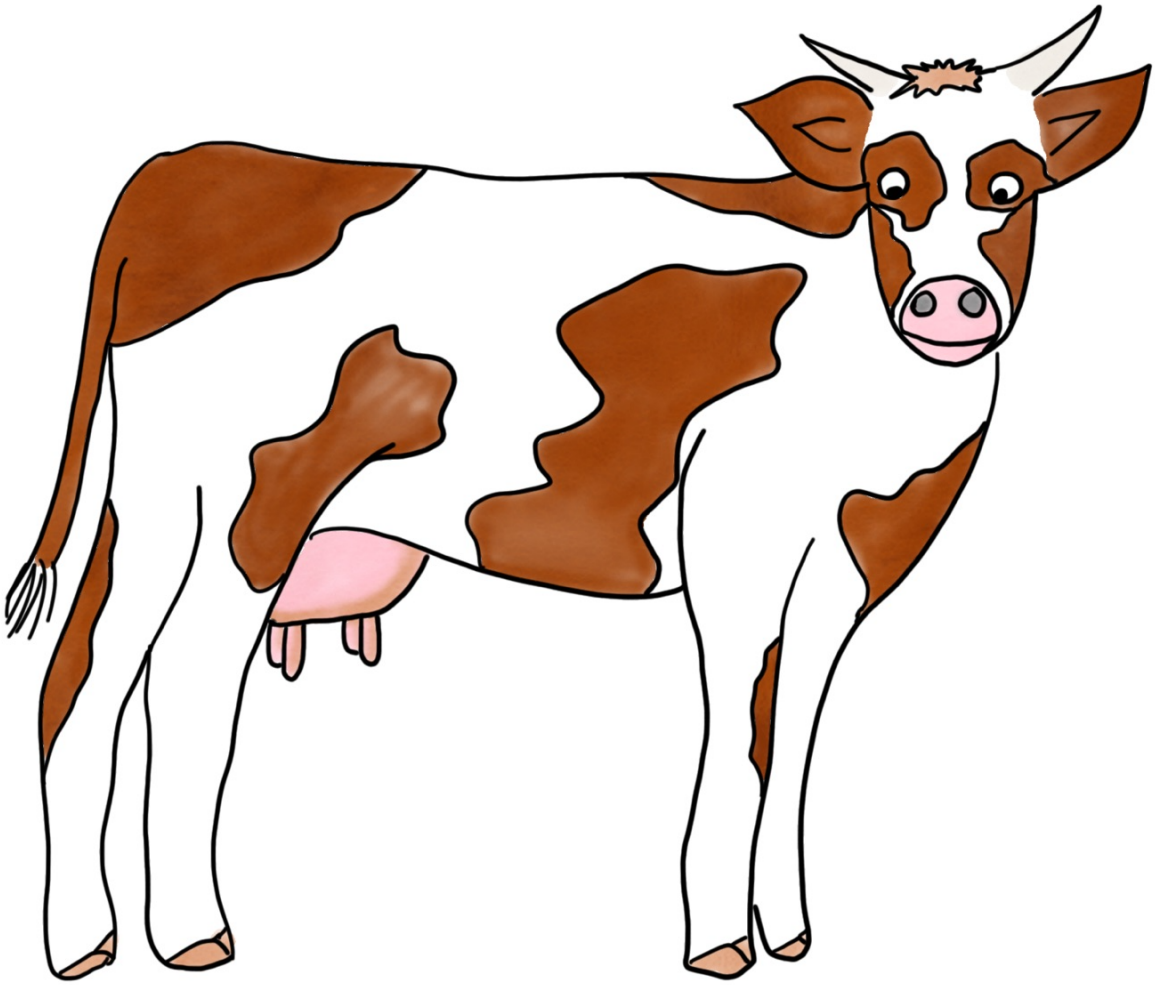

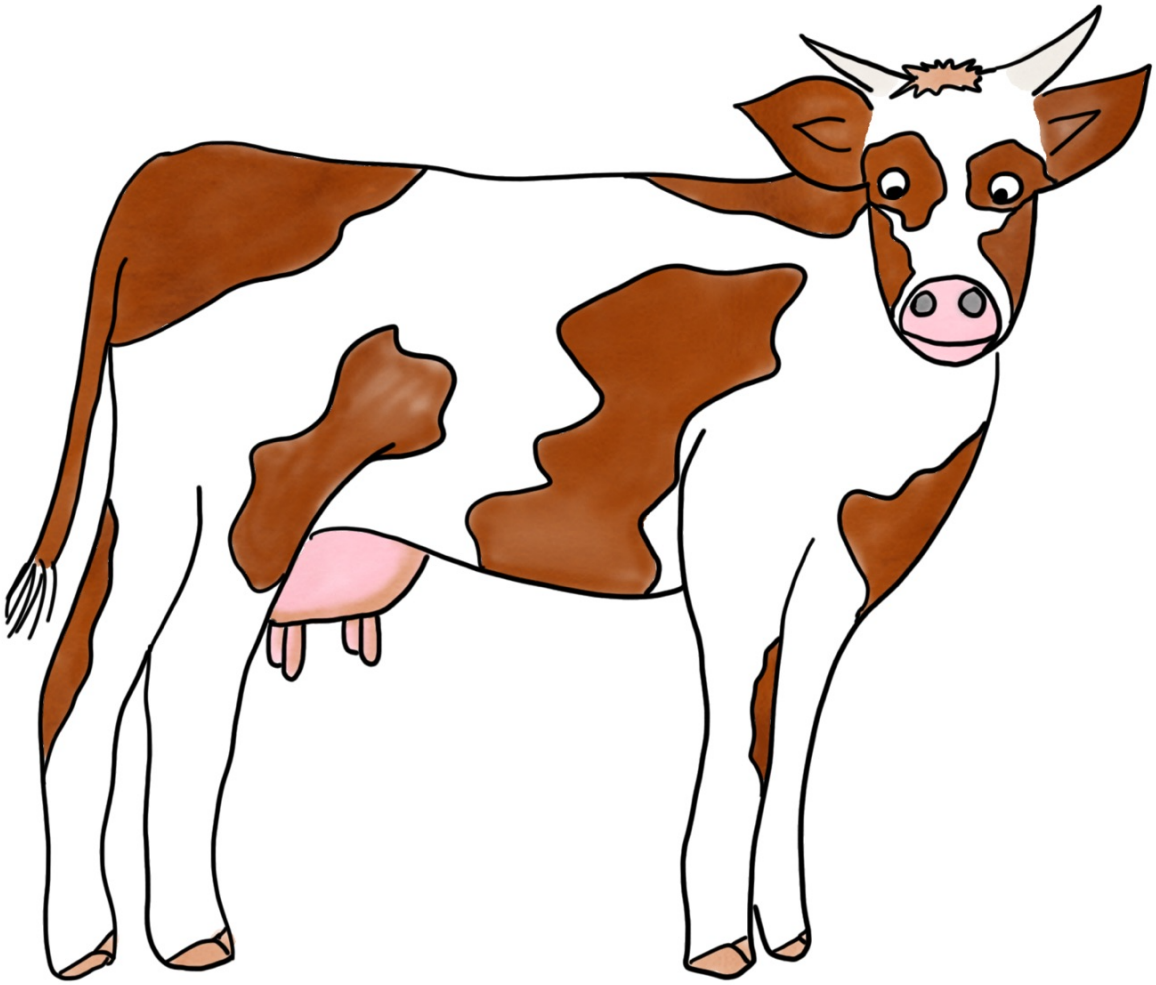

Vorlage – Hühner

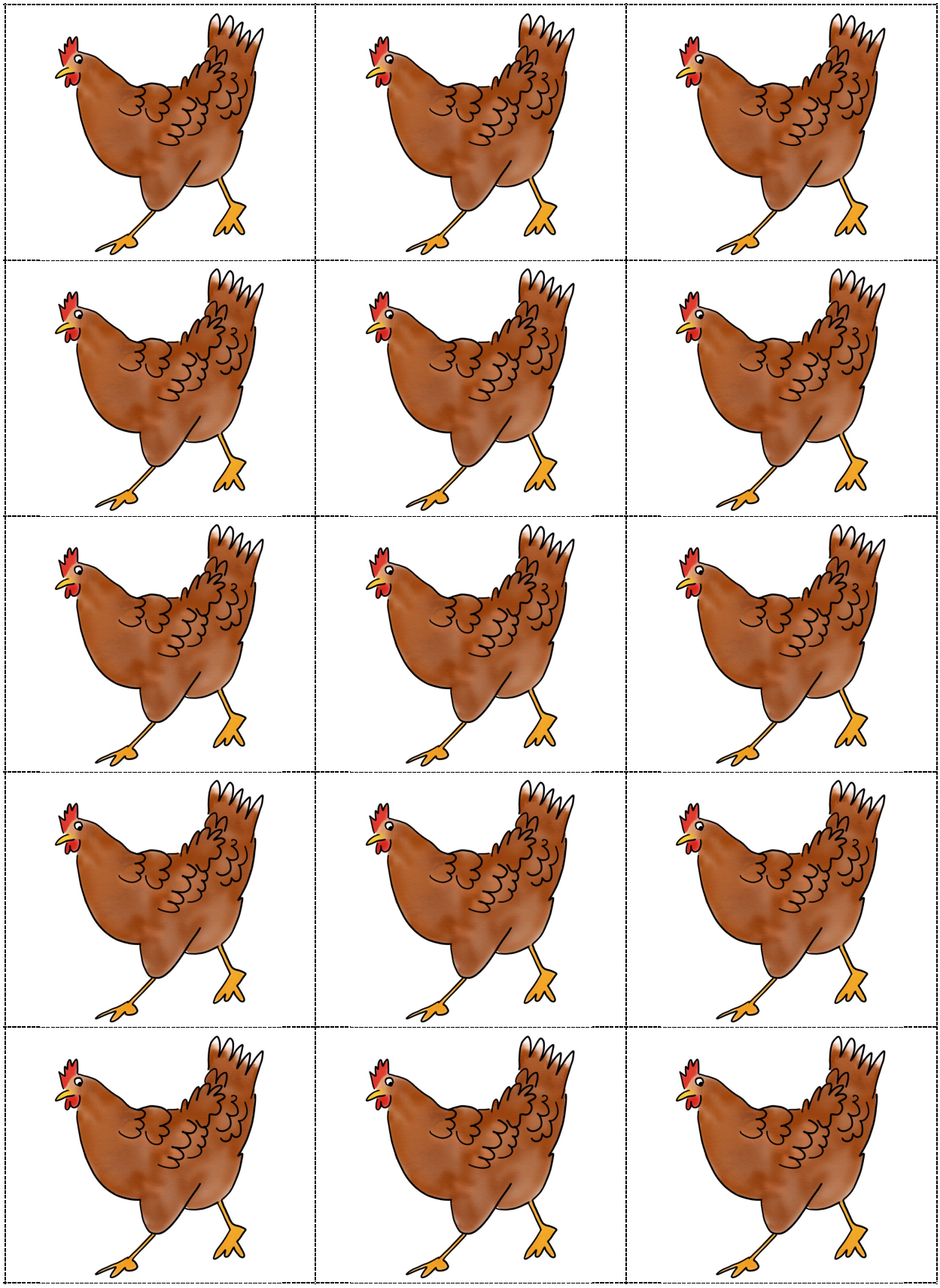

Vorlage – Kühe

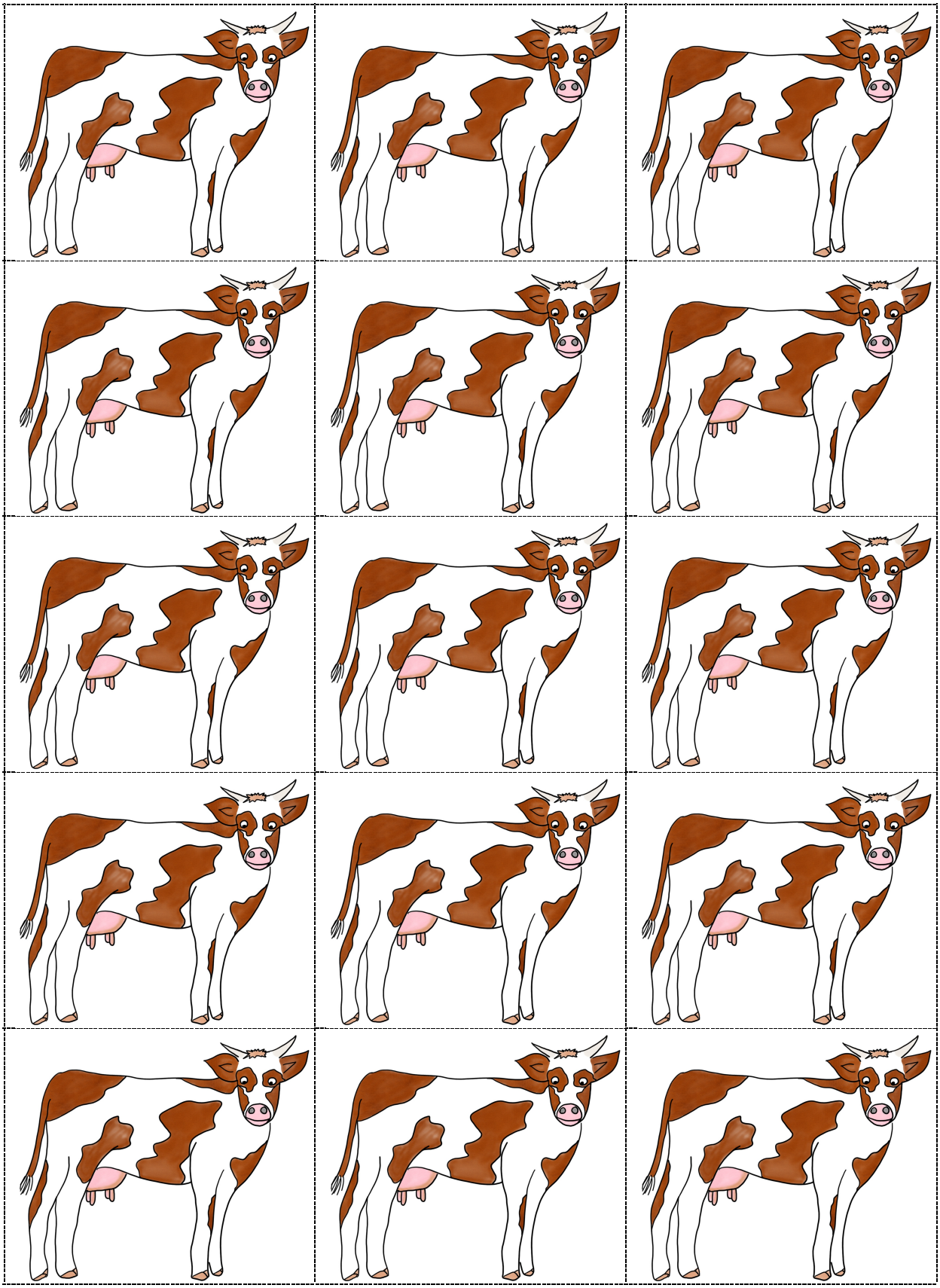

Vorlage – Trefferstreifen

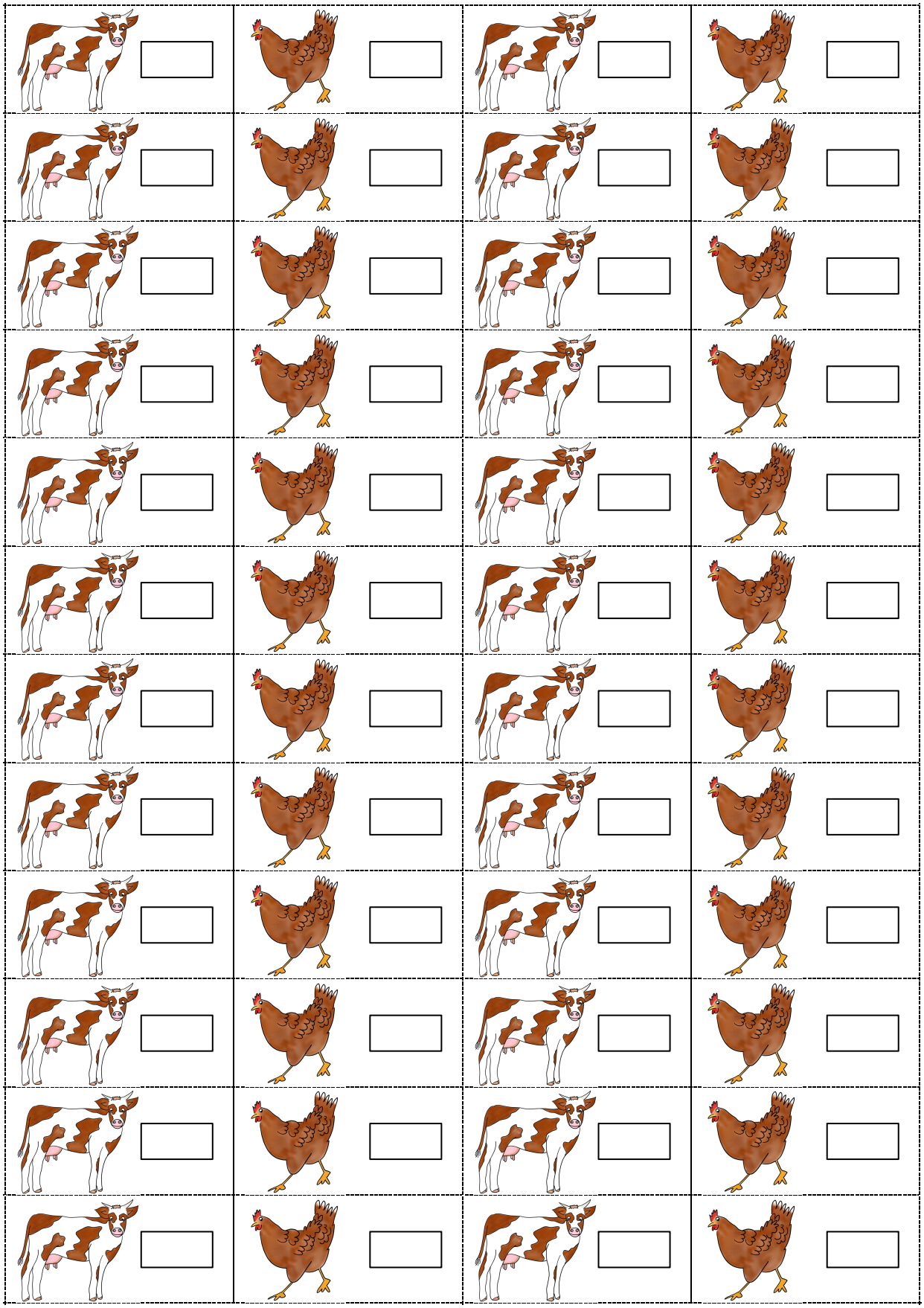

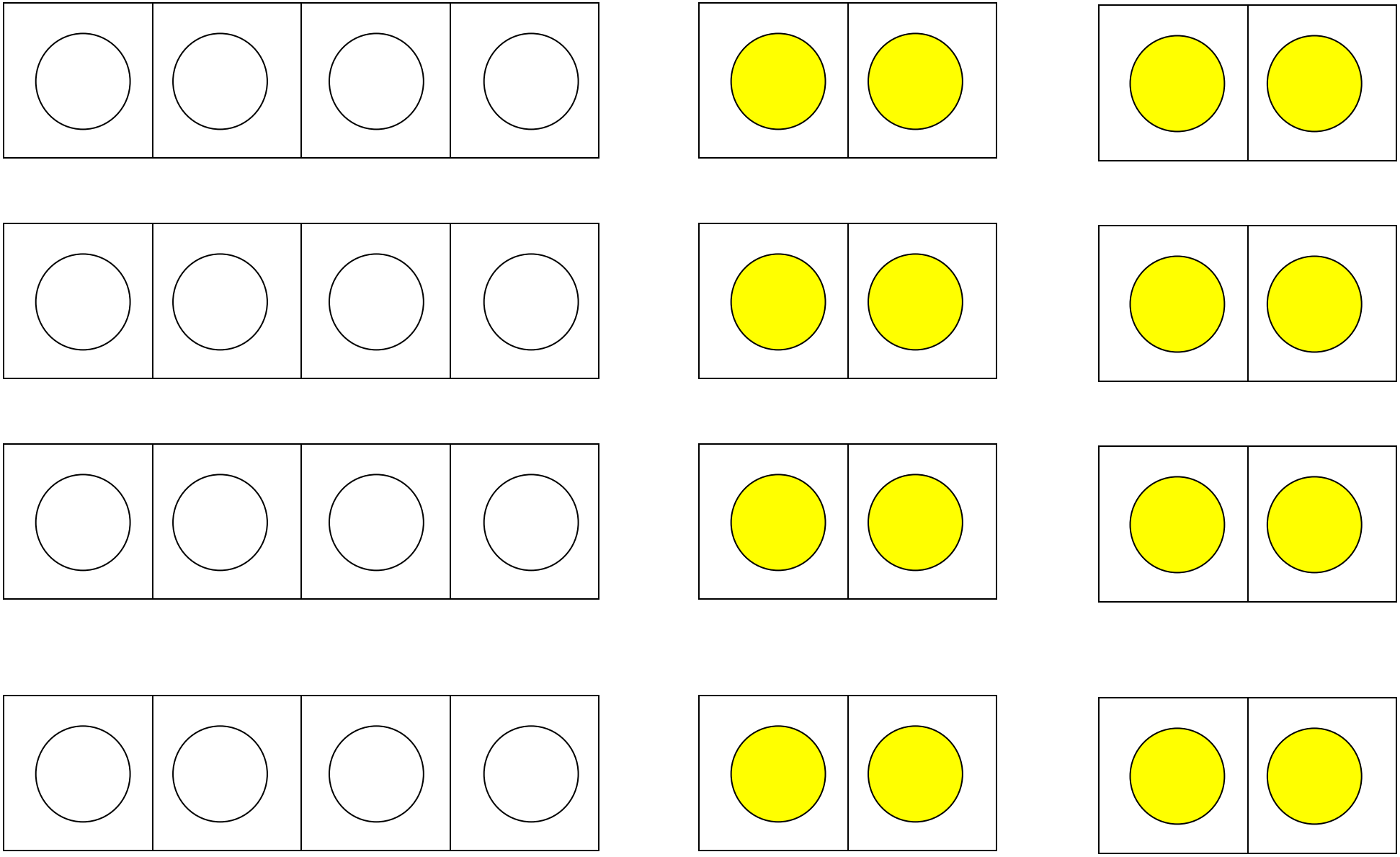

Materialpaket Klasse 3

-

Hirsche und Spechte

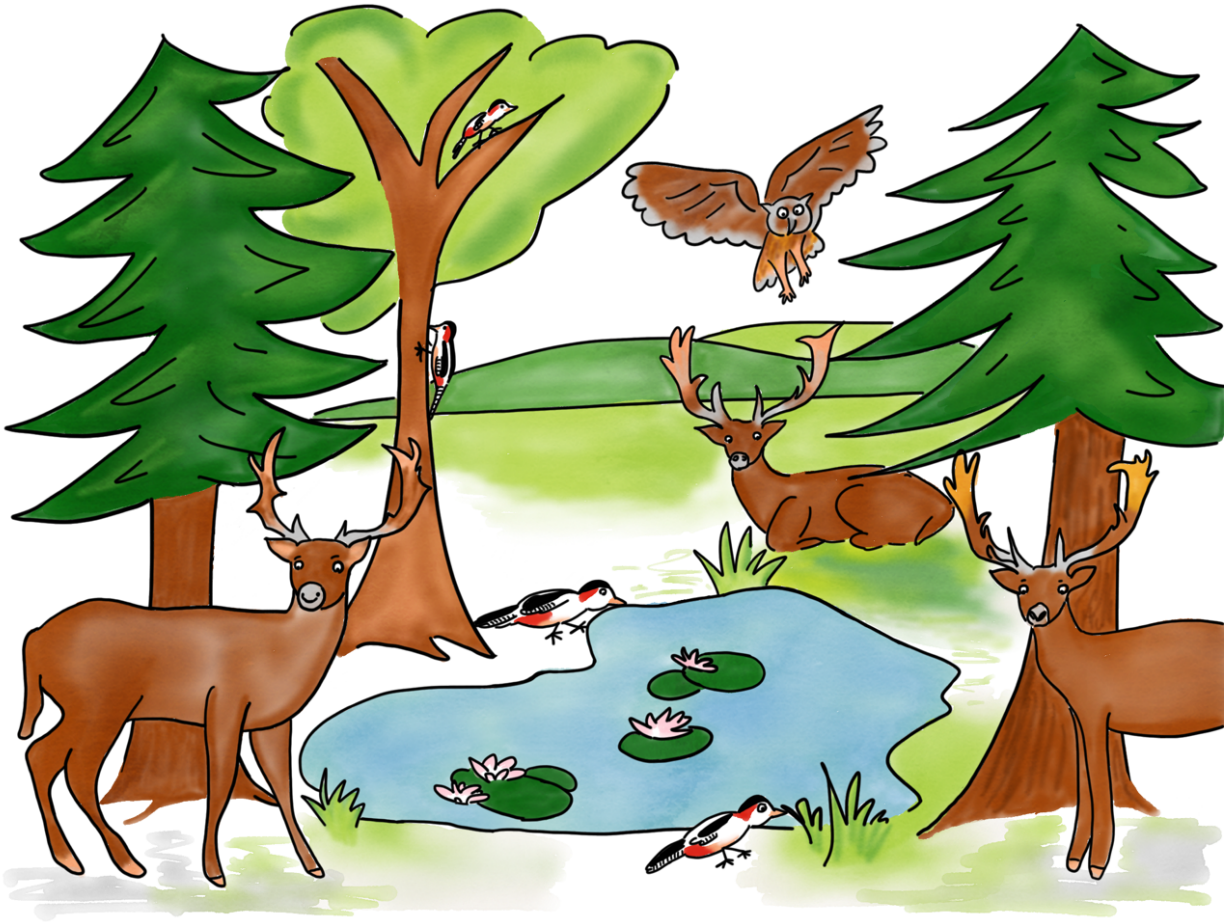

CC BY 4.0 SINUS Profil Mathematik an Grundschulen

ZSL

Name:_____ Datum:_____

32 Beine

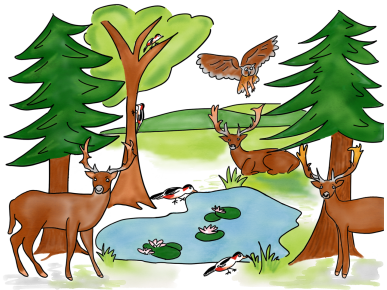

Eine Eule fliegt über den See im Wald. Dort leben Hirsche und Spechte. Einige davon sitzen am Ufer. Die Eule zählt 32 Beine. Wie viele Hirsche und Spechte könnten es sein?

CC BY 4.0 SINUS Profil Mathematik an Grundschulen

Name:_____ Datum:_____

64 Beine

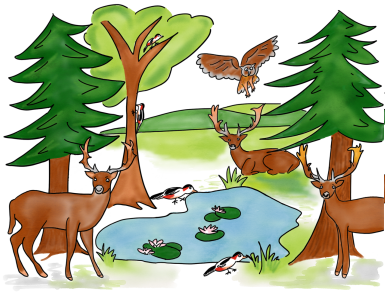

Eine Eule fliegt über den See im Wald. Dort leben Hirsche und Spechte. Einige davon sitzen am Ufer. Die Eule zählt 64 Beine. Wie viele Hirsche und Spechte könnten es sein?

CC BY 4.0 SINUS Profil Mathematik an Grundschulen

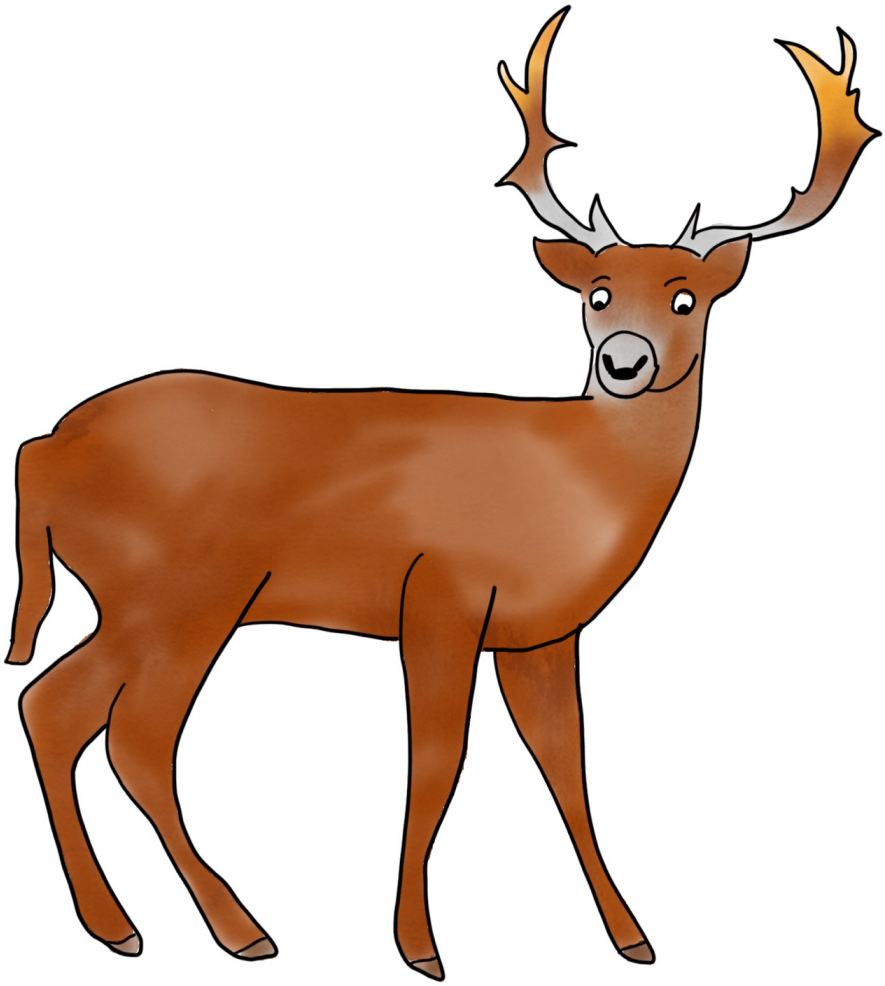

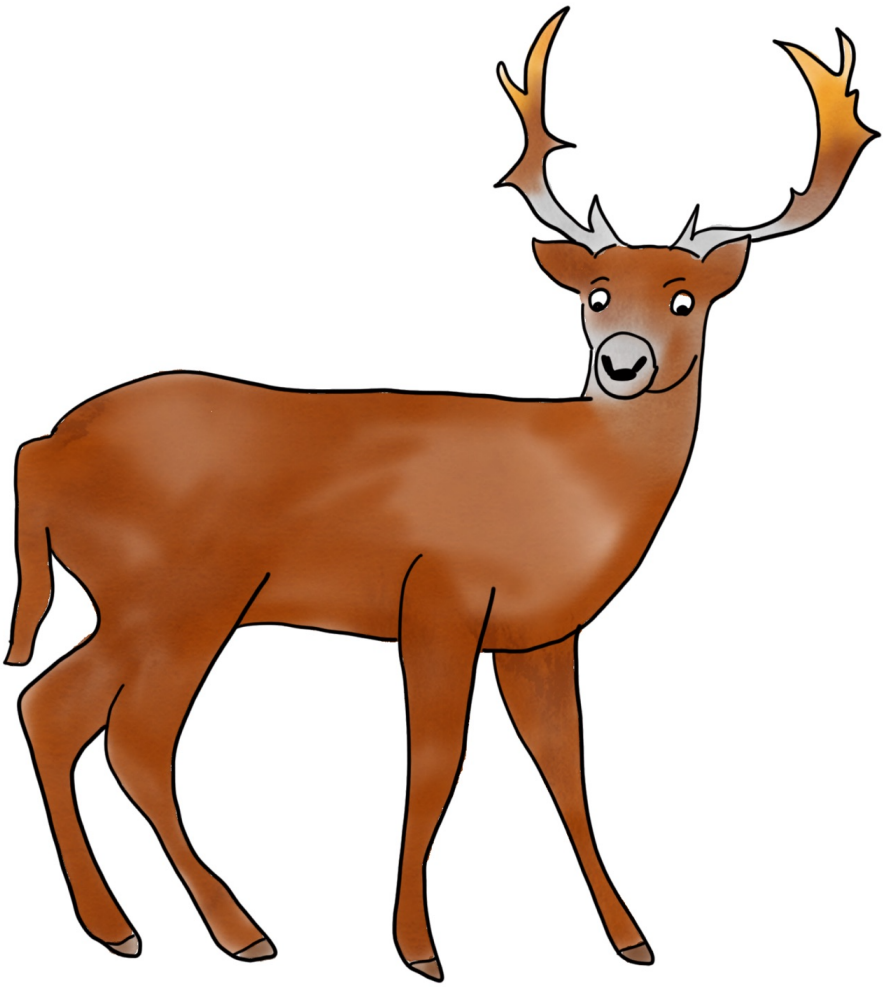

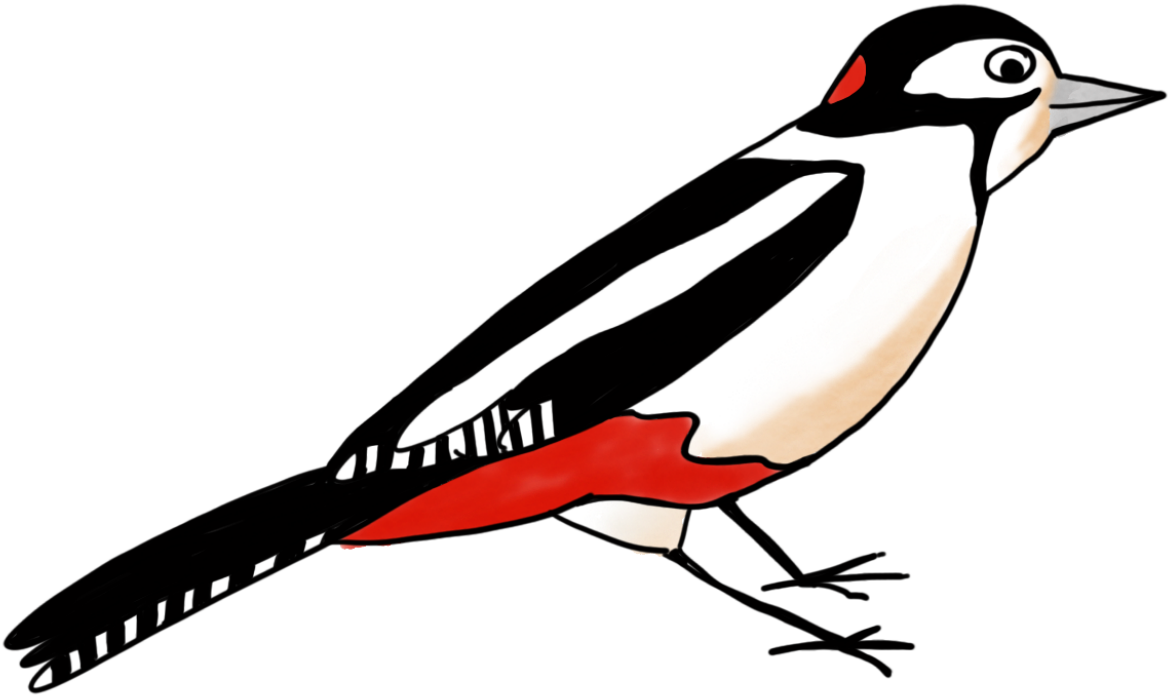

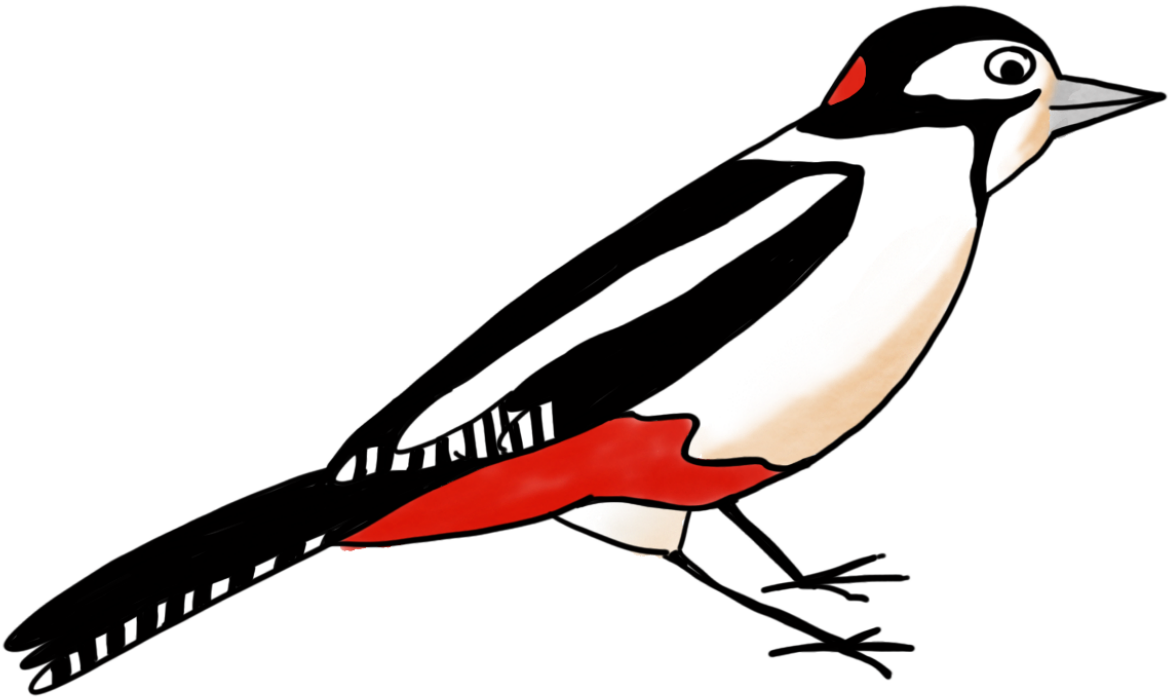

Vorlage – Hirsche

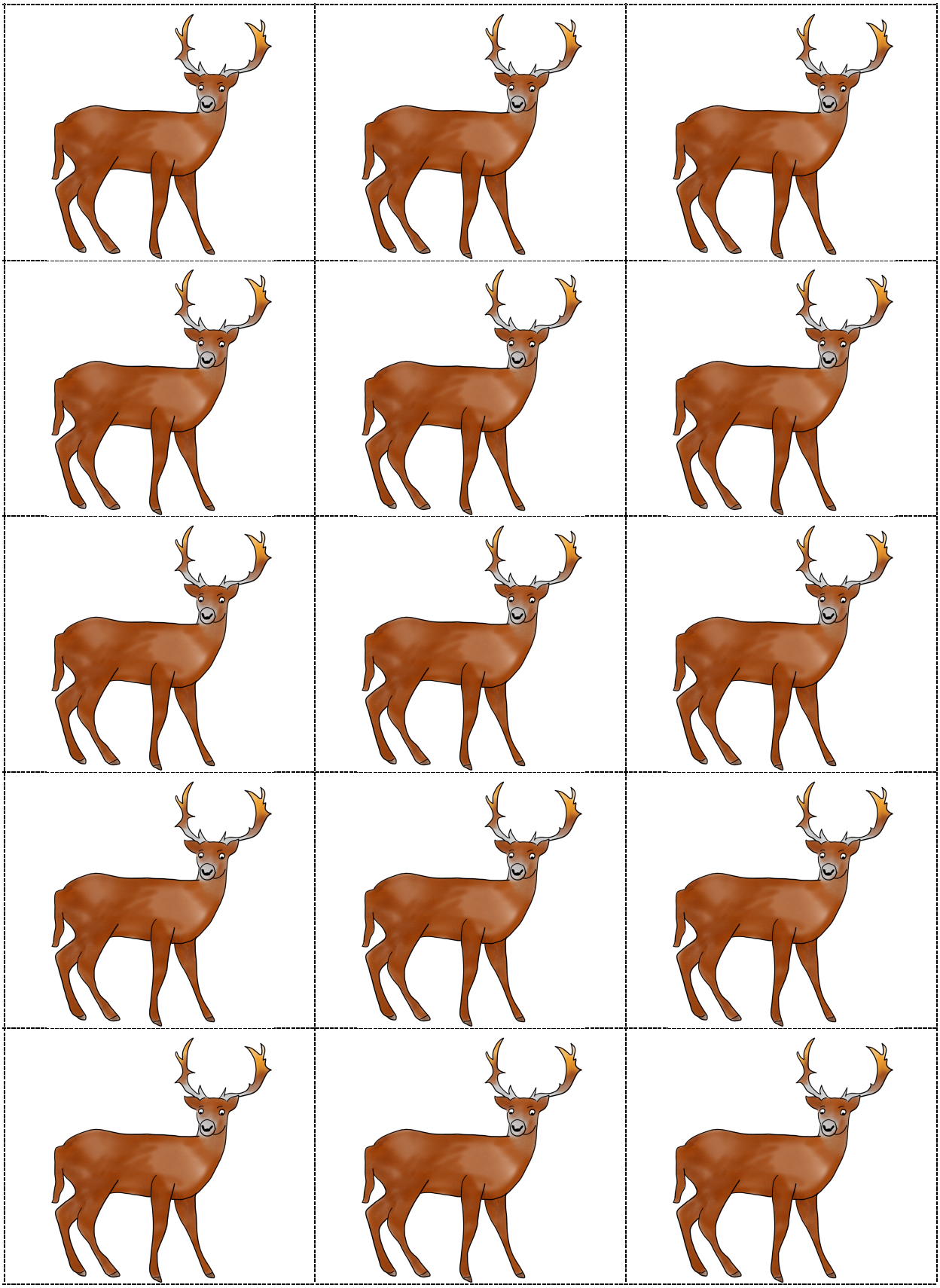

Vorlage – Spechte

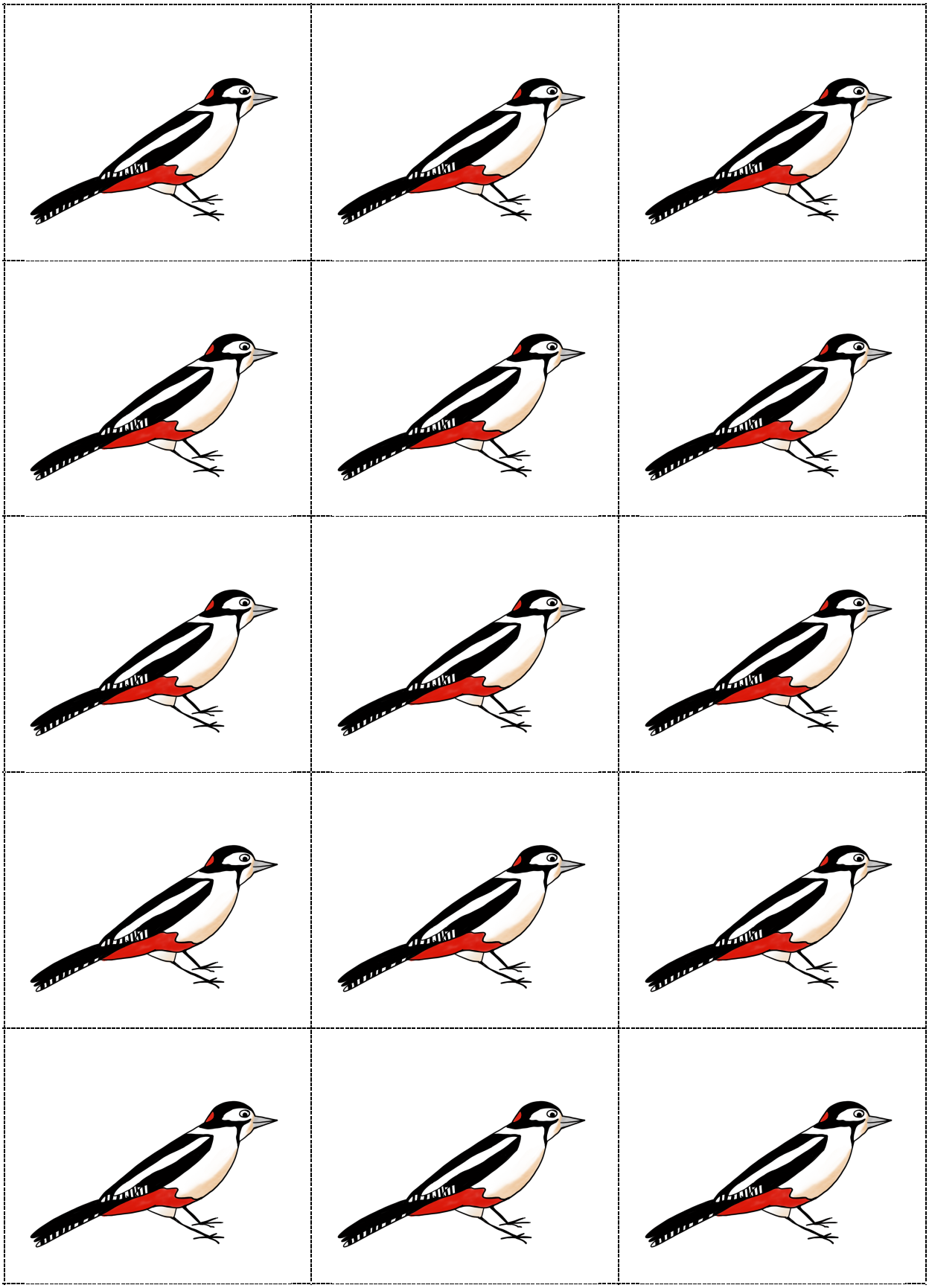

Vorlage – Trefferstreifen

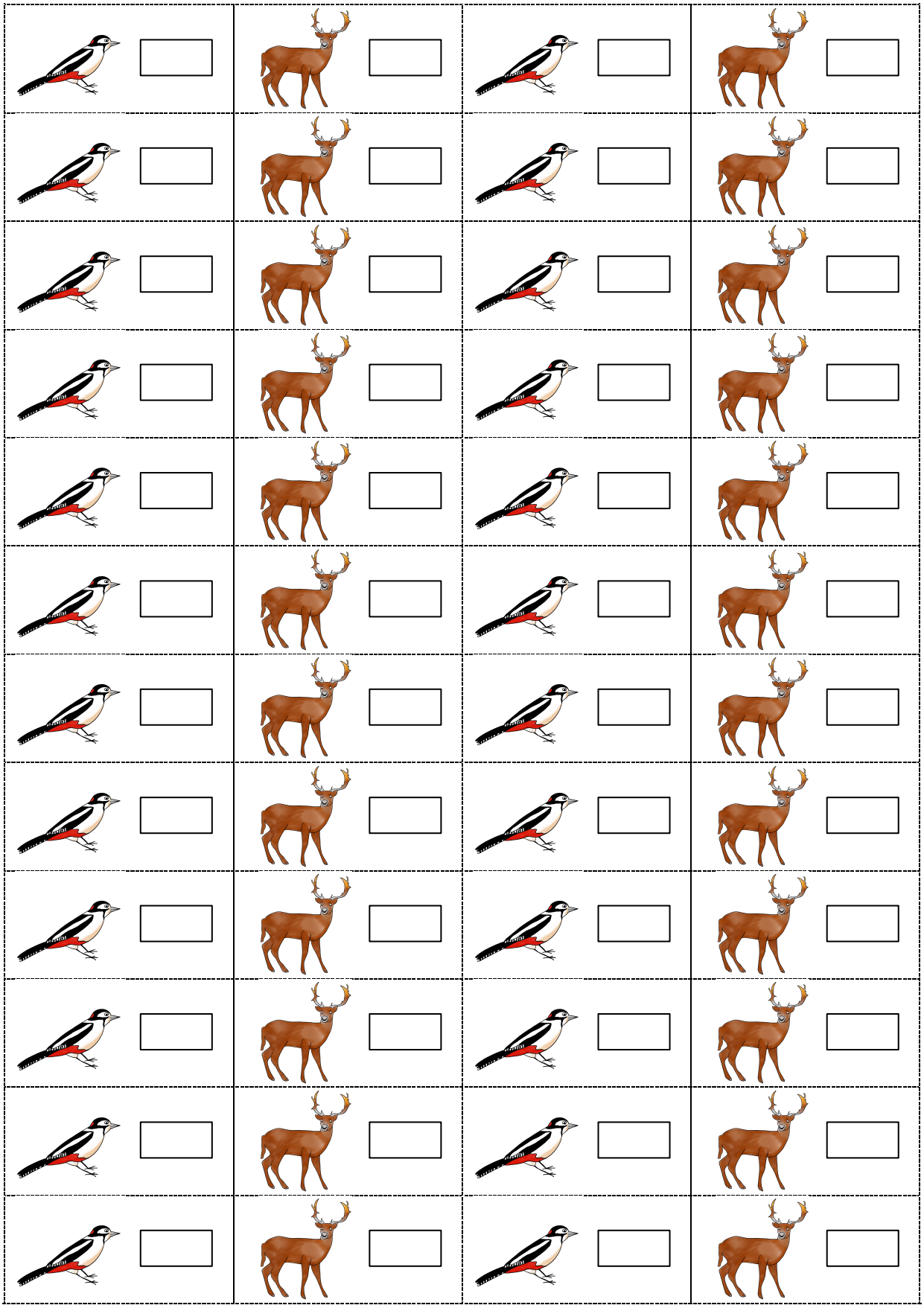

Materialpaket Klasse 4

-

Käfer, Spinnen (und Frösche)

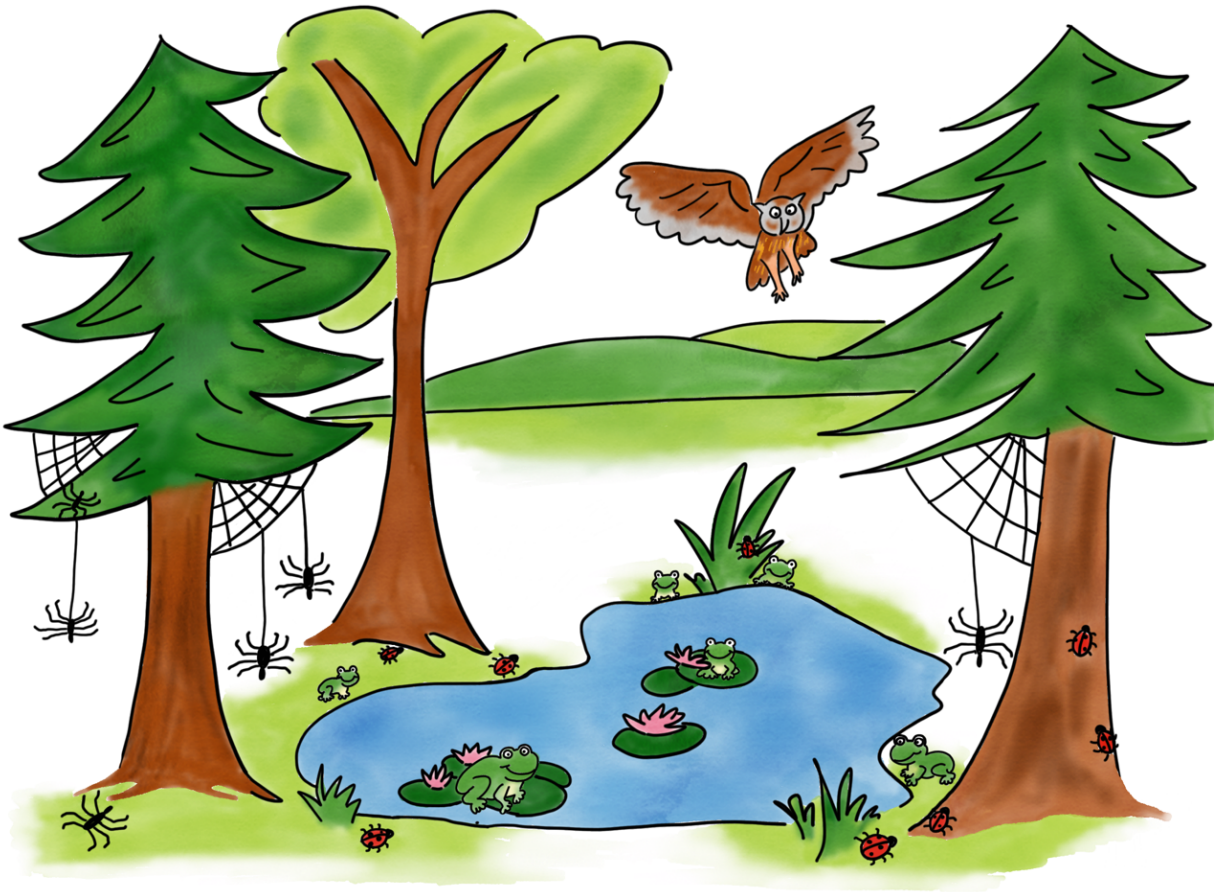

CC BY 4.0 SINUS Profil Mathematik an Grundschulen

ZSL

Name:_____ Datum:_____

84 Beine

Eine Eule fliegt über den See im Wald. Dort leben Spinnen und Käfer. Einige davon sitzen am Ufer. Die Eule zählt 84 Beine. Wie viele Spinnen und Käfer könnten es sein?

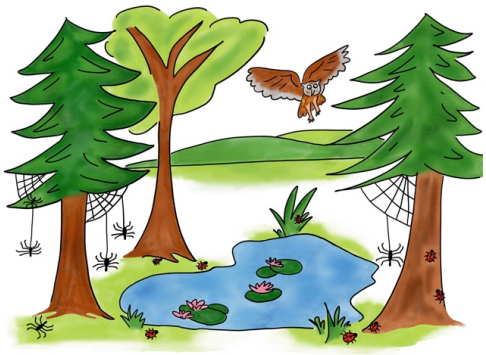

CC BY 4.0 SINUS Profil Mathematik an Grundschulen

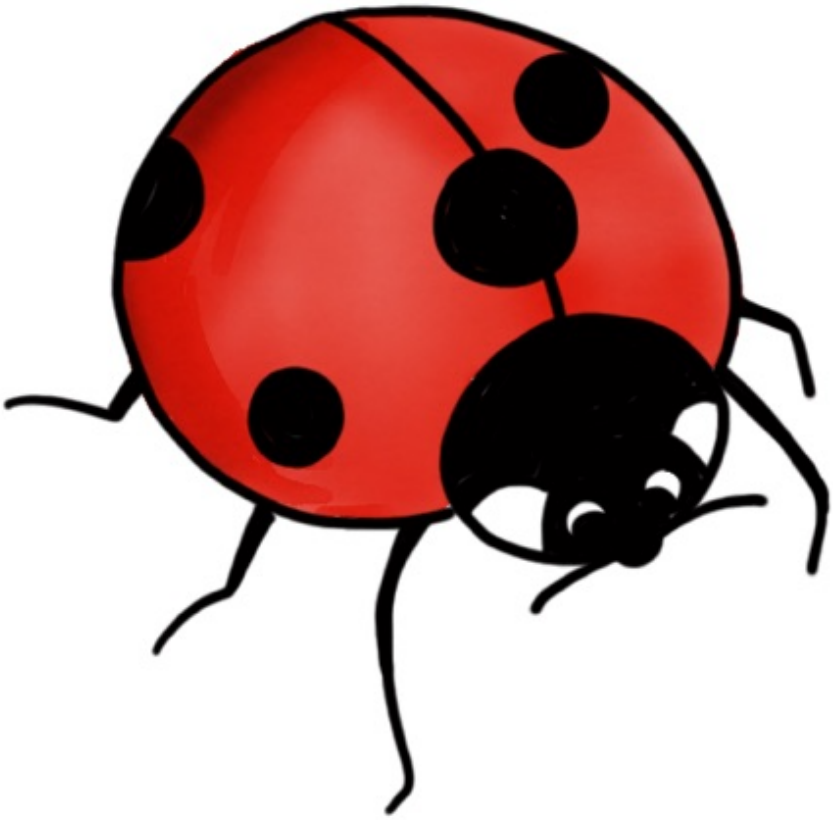

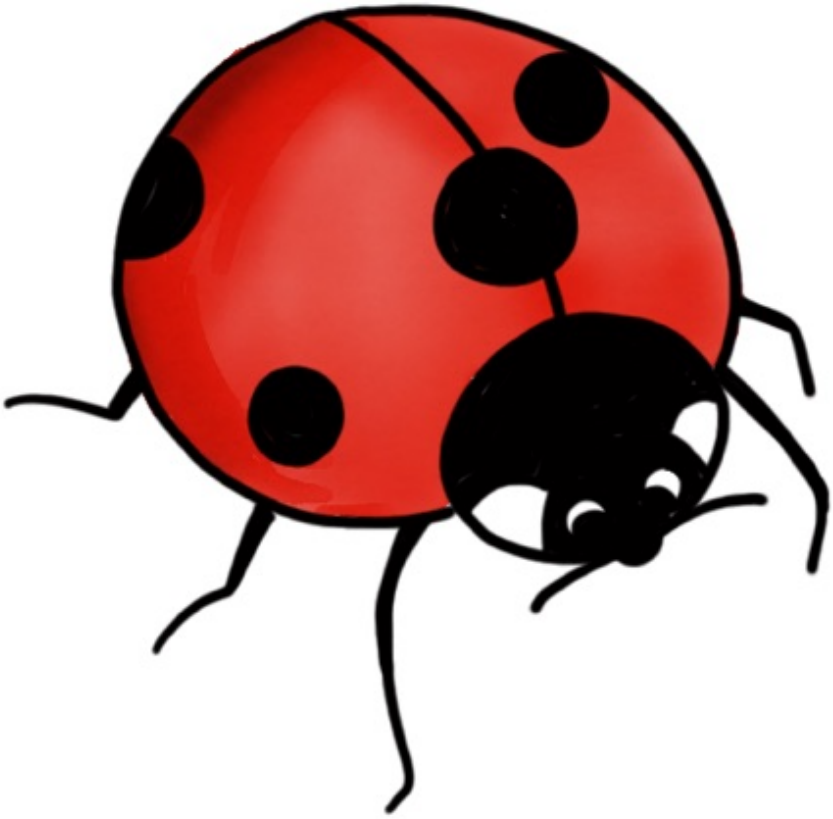

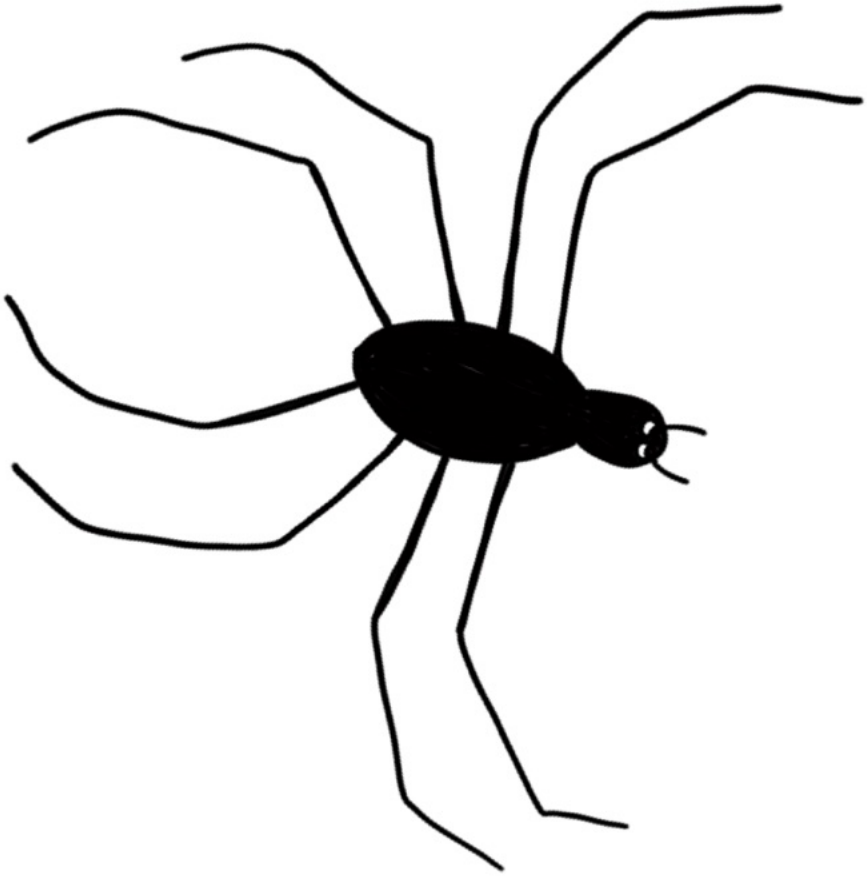

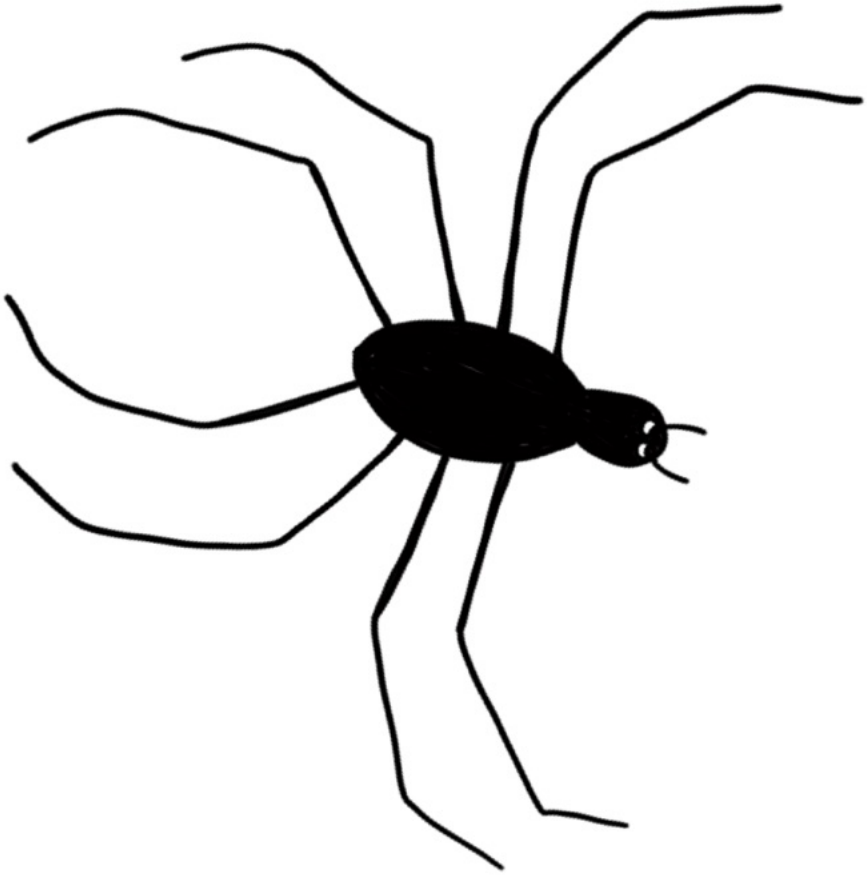

Vorlage – Käfer

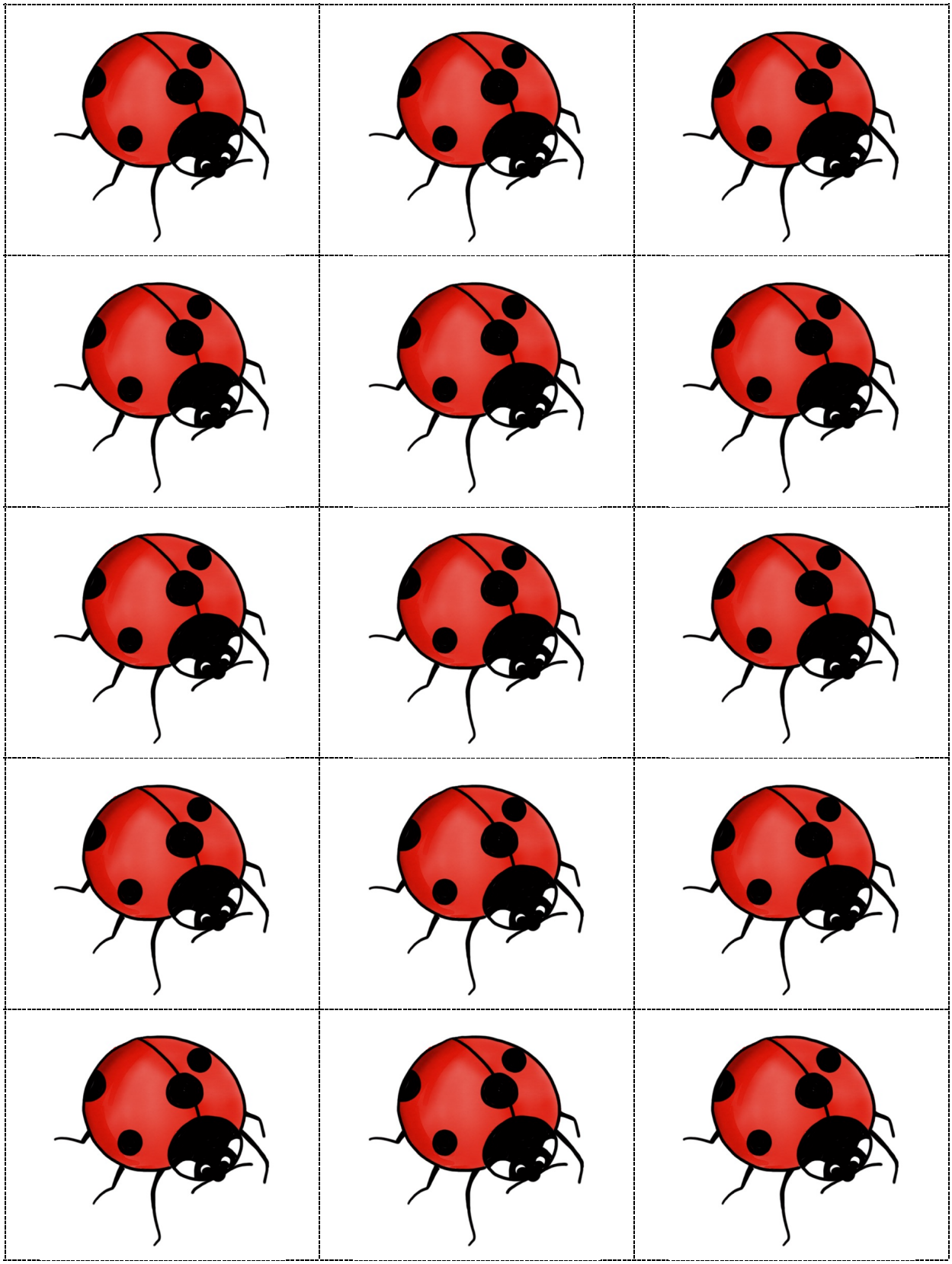

Vorlage – Spinnen

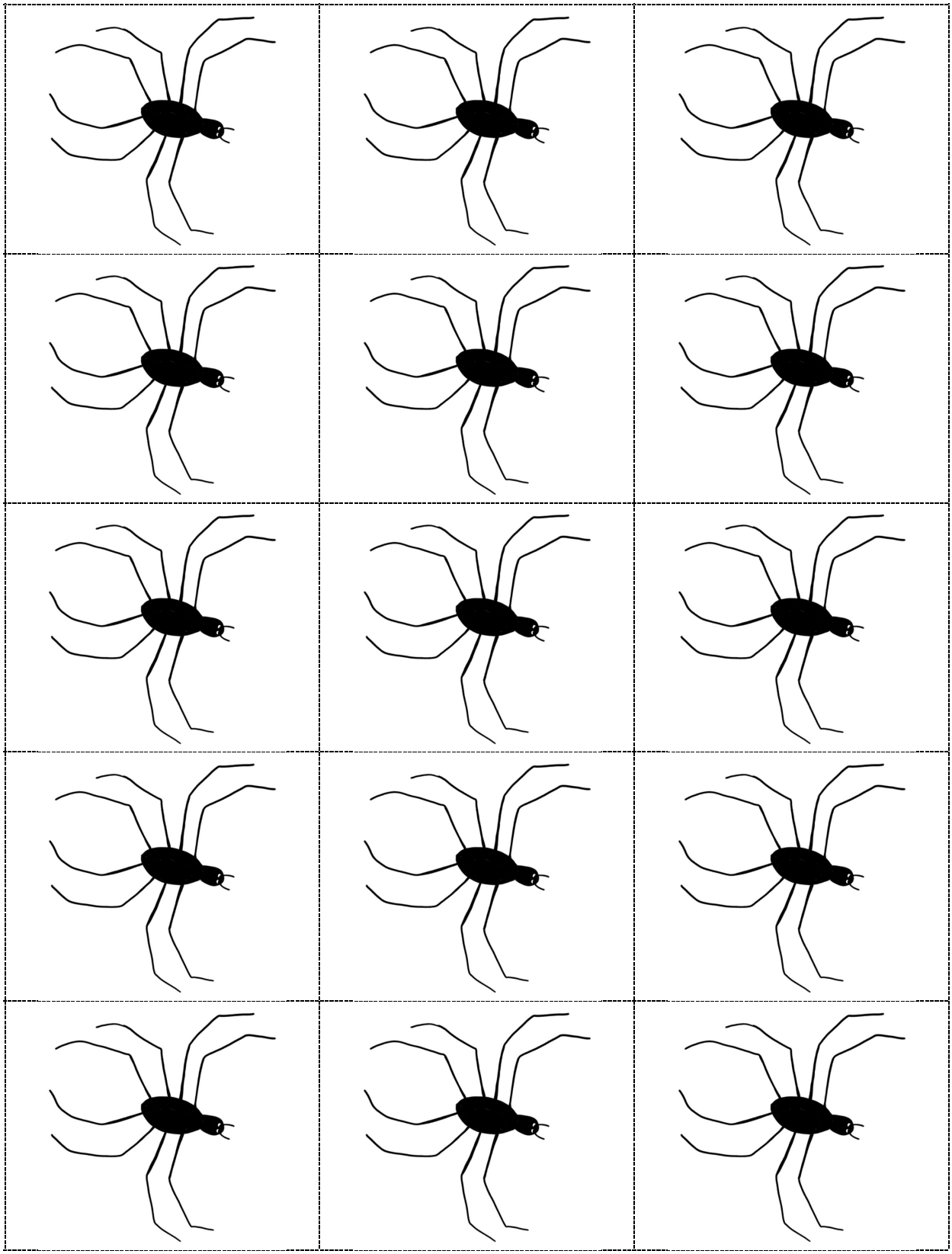

Vorlage – Trefferstreifen

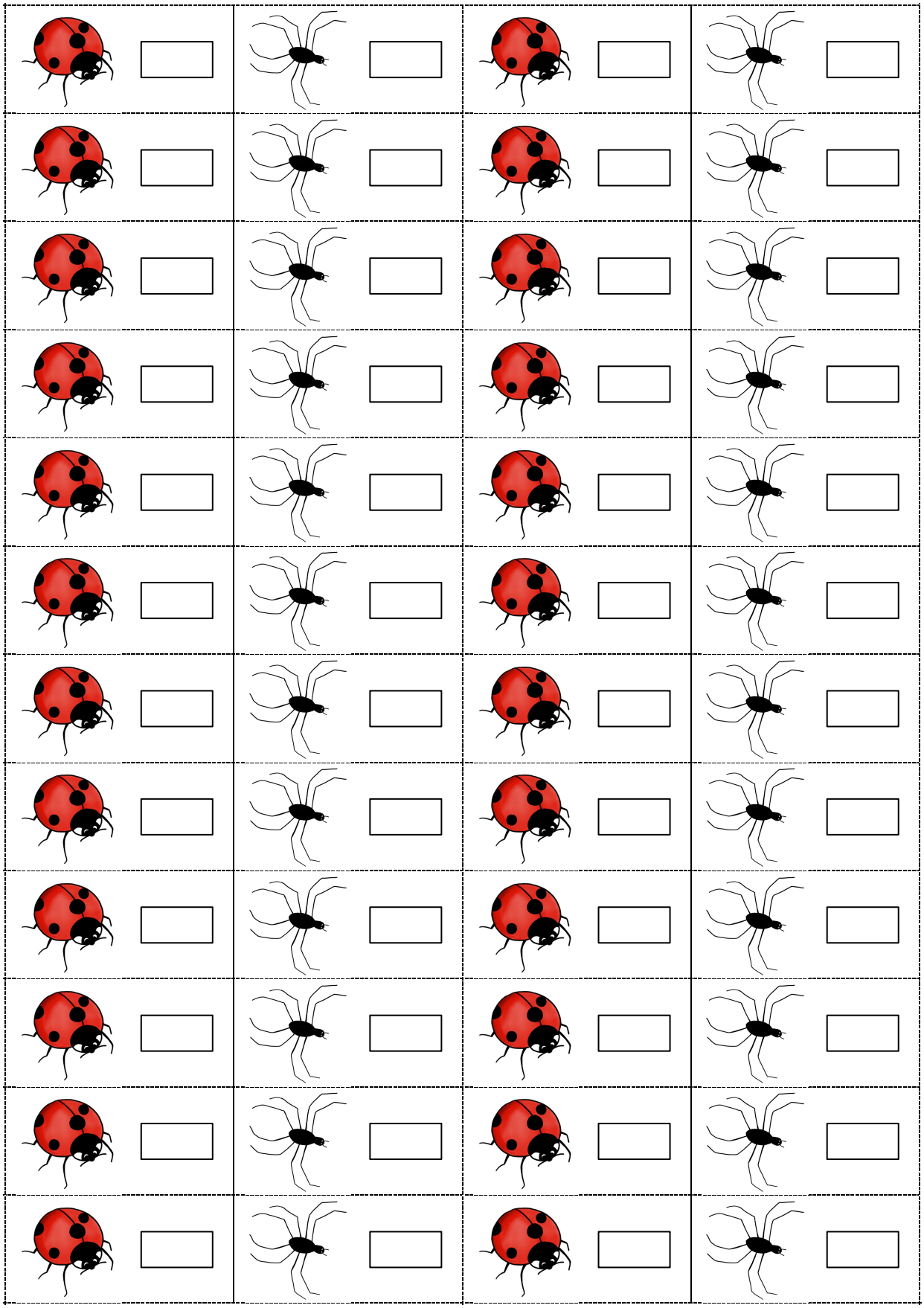

Name:_____ Datum:_____

84 Beine

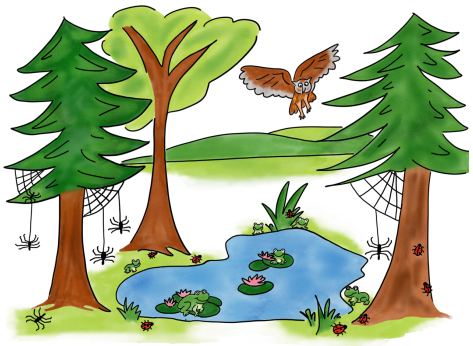

Eine Eule fliegt über den See im Wald. Dort leben Spinnen, Käfer und Frösche. Einige davon sitzen am Ufer. Die Eule zählt 84 Beine. Wie viele Spinnen, Käfer und Frösche könnten es sein?

CC BY 4.0 SINUS Profil Mathematik an Grundschulen

Vorlage – Trefferstreifen

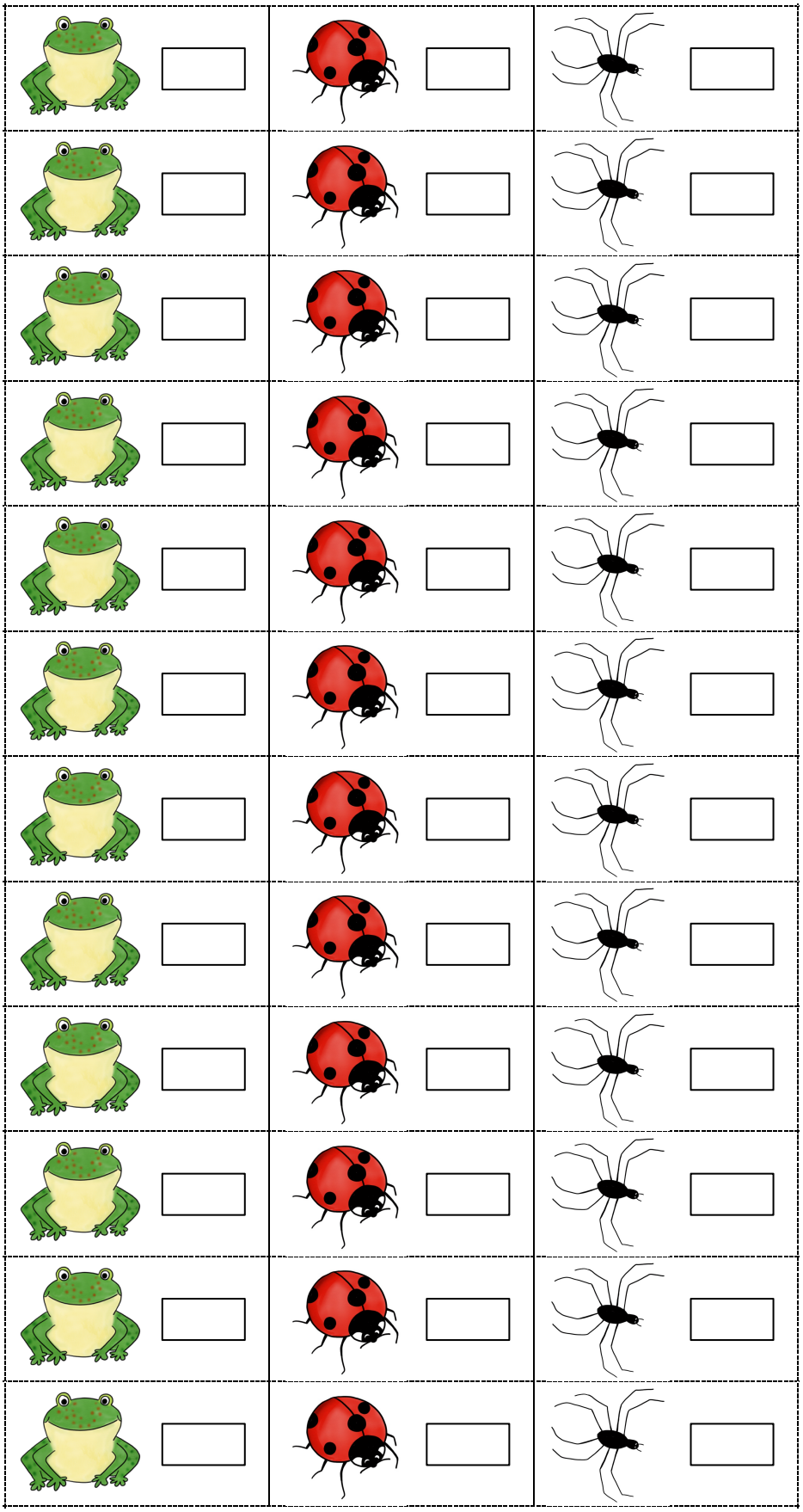

Impressum

Entwickelt von: Christoph Bigalke, Yvonne Brattoli, Stefanie Burkhardt, Sandra Christmann, Matthias Hacket, Christine Kullen

Fachliche und redaktionelle Begleitung: Konrad Eisele, Sebastian Hoene, Ute Petry, Wibke Tiedmann

Grafik: Simon Kratzer
Zeichnungen: Wibke Tiedmann

Projekt: **SINUS Profil Mathematik an Grundschulen** www.sinusprofil-bw.de

Herausgeber: Zentrum für Schulqualität und Lehrerbildung Baden-Württemberg (ZSL)
Heilbronner Straße 314, 70469 Stuttgart
Telefon: 0711 21859-0
Telefax: 0711 21859-701
E-Mail: poststelle@zsl.kv.bwl.de
Internet: www.zsl-bw.de

© 2022 ZSL - SINUS Profil Mathematik an Grundschulen

Urheberrecht: Das Werk einschließlich aller seiner Teile ist urheberrechtlich geschützt.
Unbenommen davon wird das Werk unter der Lizenz Creative Commons Namensnennung 4.0 International (CC BY 4.0) publiziert.
Den vollständigen Lizenztext finden Sie unter: https://creativecommons.org/licenses/by/4.0/legalcode.
Als Namensnennung ist „SINUS Profil Mathematik an Grundschulen“ vorgesehen.
Von der Lizenz ausgenommen sind alle Fotos, Schülerdokumente sowie das Logo des ZSL und der Akademie für Innovative Bildung und Management Heilbronn- Franken gemeinnützige GmbH.

Die Urheberrechte der Copyrightinhaber werden ausdrücklich anerkannt. Sollten dennoch in einzelnen Fällen Urheberrechte nicht berücksichtig worden sein, wenden Sie sich bitte an den Herausgeber.